CAT 2017 Shift-2

All rights reserved. No part of this publication may be reproduced, distributed, or transmitted in any form or by any means, electronic, mechanical, photocopying, recording or otherwise, or stored in any retrieval system of any nature without the permission of cracku.in, application for which shall be made to support@cracku.in

Downloaded from cracku.in

VARC

Instructions

The passage below is accompanied by a set of six questions. Choose the best answer to each question.

Creativity is at once our most precious resource and our most inexhaustible one. As anyone who has ever spent any time with children knows, every single human being is born creative; every human being is innately endowed with the ability to combine and recombine data, perceptions, materials and ideas, and devise new ways of thinking and doing. What fosters creativity? More than anything else: the presence of other creative people. The big myth is that creativity is the province of great individual geniuses. In. fact creativity is a social process. Our biggest creative breakthroughs come when people learn from, compete with, and collaborate with other people.

Cities are the true fonts of creativity... With their diverse populations, dense social networks, and public spaces where people can meet spontaneously and serendipitously, they spark and catalyze new ideas. With their infrastructure for finance, organization and trade, they allow those ideas to be swiftly actualized.

As for what staunches creativity, that's easy, if ironic. It's the very institutions that we build to manage, exploit and perpetuate the fruits of creativity — our big bureaucracies, and sad to say, too many of our schools. Creativity is disruptive; schools and organizations are regimented, standardized and stultifying.

The education expert Sir Ken Robinson points to a 1968 study reporting on a group of 1,600 children who were tested over time for their ability to think in out-of-the-box ways. When the children were between 3 and 5 years old, 98 percent achieved positive scores. When they were 8 to 10, only 32 percent passed the same test, and only 10 percent at 13 to 15. When 280,000 25-year-olds took the test, just 2 percent passed. By the time we are adults, our creativity has been wrung out of us.

I once asked the great urbanist Jane Jacobs what makes some places more creative than others. She said, essentially, that the question was an easy one. All cities, she said, were filled with creative people; that's our default state as people. But some cities had more than their shares of leaders, people and institutions that blocked out that creativity. She called them "squelchers."

Creativity (or the lack of it) follows the same general contours of the great socio-economic divide — our rising inequality — that plagues us. According to my own estimates, roughly a third of us across the United States, and perhaps as much as half of us in our most creative cities — are able to do work which engages our creative faculties to some extent, whether as artists, musicians, writers, techies, innovators, entrepreneurs, doctors, lawyers, journalists or educators — those of us who work with our minds. That leaves a group that I term "the other 66 percent," who toil in low-wage rote and rotten jobs — if they have jobs at all — in which their creativity is subjugated, ignored or wasted.

Creativity itself is not in danger. It's flourishing is all around us — in science and technology, arts and culture, in our rapidly revitalizing cities. But we still have a long way to go if we want to build a truly creative society that supports and rewards the creativity of each and every one of us.

Question 1

In the author's view, cities promote human creativity for all the following reasons EXCEPT that they

A contain spaces that enable people to meet and share new ideas.

B expose people to different and novel ideas, because they are home to varied groups of people.

C provide the financial and institutional networks that enable ideas to become reality.

D provide access to cultural activities that promote new and creative ways of thinking.

Answer: D

Explanation:
In the paragraph starting with 'cities are true fronts of creativity', author mentions that cities have diverse population.
The author also mentions that cities provide the space where people can meet and share ideas. Then, the author discusses the financial and organizational infrastructure that cities provide for ideas to flourish.
No where has it been mentioned that cities provide access to cultural activities. We cannot infer option D from the passage.

Therefore, option D is the right answer.

Downloaded from cracku.in

Join CAT 2022 Online Coaching

Question 2

The author uses 'ironic' in the third paragraph to point out that

A people need social contact rather than isolation to nurture their creativity.

B institutions created to promote creativity eventually stifle it.

C the larger the creative population in a city, the more likely it is to be stifled.

D large bureaucracies and institutions are the inevitable outcome of successful cities.

Answer: B

Explanation:
'Irony' is a term used to define an activity defeating its very purpose. Therefore, the answer must be along similar lines - a method or activity that stifles its purpose.

In the passage (1968 survey), the author describes how schools and colleges, the institutions that were supposed to foster creativity, stifle it. Also, in the paragraph preceding the paragraph about survey, the author mentions explicitly that the institutes created to promote creativity stifle it. Therefore, option B is the right answer.

Question 3

The central idea of this passage is that

A social interaction is necessary to nurture creativity.

B creativity and ideas are gradually declining in all societies.

C the creativity divide is widening in societies in line with socio-economic trends.

D more people should work in jobs that engage their creative faculties.

Answer: A

Explanation:
The entire passage revolves around how cities provide grounds for creativity to flourish and how our education system stifles it.

Option B states that creativity and ideas are gradually declining. But, in the last paragraph, the author mentions that 'Creativity itself is not in danger'. Therefore, we can rule out option B.

Option D states that more people must engage in creative jobs. But it cannot be said to be the central idea of the passage. As we have discussed, the passage revolves around social interaction and creativity divide. Therefore, we can eliminate option D too.

Options A and C are close. But, the author describes creativity divide more as an effect than the problem itself. Barring the last 2 paragraphs, the author describes about the importance of social interaction and how the lack of it kills creativity. Since the question is about the central idea, option A can be deemed a better fit than option C.

Therefore, option A is the right answer.

Question 4

Jane Jacobs believed that cities that are more creative

A have to struggle to retain their creativity.

B have to 'squelch' unproductive people and promote creative ones.

C have leaders and institutions that do not block creativity.

D typically do not start off as creative hubs.

Answer: C

Downloaded from cracku.in

Explanation:
In the passage, the author clearly describes that Jane Jacobs attributes creativity to the type of leaders. From the paragraph about 'squelchers', we can infer that Jane Jacobs holds leaders responsible for the creativity of the people. Therefore, option C is the right answer.

Take 3 Free CAT Mocks (With Solutions)

Question 5

The 1968 study is used here to show that

A as they get older, children usually learn to be more creative.

B schooling today does not encourage creative thinking in children.

C the more children learn, the less creative they become.

D technology today prevents children from being creative.

Answer: B

Explanation:
There has been no talk about technology in the entire passage. Therefore, we can eliminate option B straight away.
Also, option A states that children become more creative as they get older. However, the exact opposite has been discussed in the passage. Therefore, we can eliminate option A too.
Among options B and C, option C attributes reduction in creativity to learning more. But, in the paragraph about 'what staunches creativity', the author mentions that institutions that were created to promote creativity stifle it. He then produces the 1968 study as a validation of the argument. Therefore, the author implies that schools and colleges stifle creativity.

Hence, option B is the right answer.

Question 6

The author's conclusions about the most 'creative cities' in the US (paragraph 6) are based on his assumption that

A people who work with their hands are not doing creative work.

B more than half the population works in non-creative jobs.

C only artists, musicians, writers, and so on should be valued in a society.

D most cities ignore or waste the creativity of low-wage workers.

Answer: A

Explanation:
In the paragraph regarding creative cities, the author makes a remark that the creativity of only those people who work with their mind are utilized. Therefore, we can infer that the author thinks that the creativity of people who do not work with their minds (who work with their hands) is not utilized. Therefore, option A is the right answer.

Instructions

The passage below is accompanied by a set of six questions. Choose the best answer to each question.

During the frigid season... it's often necessary to nestle under a blanket to try to stay warm. The temperature difference between the blanket and the air outside is so palpable that we often have trouble leaving our warm refuge. Many plants and animals similarly hunker down, relying on snow cover for safety from winter's harsh conditions. The small area between the snowpack and the ground, called the subnivium... might be the most important ecosystem that you have never heard of.

The subnivium is so well-insulated and stable that its temperature holds steady at around 32 degree Fahrenheit (0 degree Celsius). Although that might still sound cold, a constant temperature of 32 degree Fahrenheit can often be 30 to 40 degrees warmer than the air temperature during the peak of winter. Because of this large temperature difference, a wide variety of species...depend on the subnivium for winter protection.

Downloaded from cracku.in

For many organisms living in temperate and Arctic regions, the difference between being under the snow or outside it is a matter of life and death. Consequently, disruptions to the subnivium brought about by climate change will affect everything from population dynamics to nutrient cycling through the ecosystem.

The formation and stability of the subnivium requires more than a few flurries. Winter ecologists have suggested that eight inches of snow is necessary to develop a stable layer of insulation. Depth is not the only factor, however. More accurately, the stability of the subnivium depends on the interaction between snow depth and snow density. Imagine being under a stack of blankets that are all flattened and pressed together. When compressed, the blankets essentially form one compacted layer. In contrast, when they are lightly placed on top of one another, their insulative capacity increases because the air pockets between them trap heat. Greater depths of low-density snow are therefore better at insulating the ground.

Both depth and density of snow are sensitive to temperature. Scientists are now beginning to explore how climate change will affect the subnivium, as well as the species that depend on it. At first glance, warmer winters seem beneficial for species that have difficulty surviving subzero temperatures; however, as with most ecological phenomena, the consequences are not so straightforward. Research has shown that the snow season (the period when snow is more likely than rain) has become shorter since l970. When rain falls on snow, it increases the density of the snow and reduces its insulative capacity. Therefore, even though winters are expected to become warmer overall from future climate change, the subnivium will tend to become colder and more variable with less protection from the above-ground temperatures.

The effects of a colder subnivium are complex... For example, shrubs such as crowberry and alpine azalea that grow along the forest floor tend to block the wind and so retain higher depths of snow around them. This captured snow helps to keep soils insulated and in turn increases plant decomposition and nutrient release. In field experiments, researchers removed a portion. of the snow cover to investigate the importance of the subnivium's insulation. They found that soil frost in the snow-free area resulted in damage to plant roots and sometimes even the death of the plant.

Question 7

The purpose of this passage is to

A introduce readers to a relatively unknown ecosystem: the subnivium.

B explain how the subnivium works to provide shelter and food to several species.

C outline the effects of climate change on the subnivium.

D draw an analogy between the effect of blankets on humans and of snow cover on species living in the subnivium.

Answer: C

Explanation:
The entire passage revolves around the effects of climate change on subnivium.
We can eliminate option D directly as it talks about a small illustration. It cannot be said to be the purpose of the passage. Options A and B emphasize subnivium as the subject. However, the passage is about the effects of climate change on subnivium rather than subnivium itself. Throughout the passage, the author discusses the effects of various climatic changes and how it affects the subnivium.

Therefore, option C is the right answer.

CAT previous papers (download pdf)

Question 8

All of the following statements are true EXCEPT

A Snow depth and Snow density both influence the stability of the subnivium.

B Climate change has some positive effects on the subnivium.

C The subnivium maintains a steady temperature that can be 30 to 40 degrees warmer than the winter air temperature.

D Researchers have established the adverse effects of dwindling snow cover on the subnivium.

Answer: B

Downloaded from cracku.in

Explanation:
The author mentions that 'Both depth and density of snow are sensitive to temperature.' Therefore, we can easily eliminate option A. Option C talks about the insulating properties of subnivium which has been explicitly mentioned in the passage - 'Although that might still sound cold, a constant temperature of 32°F can often be 30 to 40 degrees warmer than the air temperature during the peak of winter.' Therefore, we can eliminate option C too.

Option D states that researchers have established the adverse effects of the dwindling snow cover in subnivium. From the line starting with 'research has shown that...', we can infer that the effects of the dwindling snow cover on subnivium has been established.

The entire passage does not discuss any positive effect of climate change on the subnivium. Therefore, we can say that option B is the right answer.

Question 9

Based on this extract, the author would support which one of the following actions?

A The use of snow machines in winter to ensure snow cover of at least eight inches.

B Government action to curb climate change.

C Adding nutrients to the soil in winter.

D Planting more shrubs in areas of short snow season.

Answer: B

Explanation:
The author mentions in the passage that the quality of snow also plays a vital role. Therefore, maintaining 8 inches of snow with a machine will not fix the problem. Moreover, the option feels too shallow and unsustainable. Therefore, we can eliminate option A.

Option C also feels shallow and unrealistic. Moreover, it has not been mentioned that adding nutrients will fix the issue.

Option D suggests planting shrubs. But, in the last paragraph the author mentions that the effects are multilayered and complex. Options A, C, and D try to address the symptom than attacking the cause. Option B offers a more viable solution and addresses the cause of the issue rather than its manifestation. Therefore, the author is most likely to agree with option B and hence, option B is the right answer.

Question 10

In paragraph 6, the author provides the examples of crowberry and alpine azalea to demonstrate that

A Despite frigid temperatures, several species survive in temperate and Arctic regions.

B Due to frigid temperatures in the temperate and Arctic regions, plant species that survive tend to be shrubs rather than trees.

C The crowberry and alpine azalea are abundant in temperate and Arctic regions.

D The stability of the subnivium depends on several interrelated factors, including shrubs on the forest floor.

Answer: D

Explanation:
The reason for the inclusion of the shrubs must be in line with the central idea of the passage. Options A and C are too general and hence, can be ruled out easily. Option B states that plants that tend to survive turn out to be shrubs. But, it has not been mentioned anywhere in the passage.
The last paragraph clearly mentions that the effects of colder subnivium are multilayered and interrelated. The shrubs tend to prove the point. The paragraph discusses the effect on the shrubs in detail, adding substance to the statement.

Therefore, option D is the right answer.

Free CAT Preparation Video Lectures

Question 11

Which one of the following statements can be inferred from the passage?

Downloaded from cracku.in

A In an ecosystem, altering any one element has a ripple effect on all others.

B Climate change affects temperate and Artie regions more than equatorial or arid ones.

C A compact layer of wool is warmer than a similarly compact layer of goose down.

D The loss of the subnivium, while tragic, will affect only temperate and Artic regions.

Answer: A

Explanation:
Options B and D mention that it will be the arctic and the temperate regions that will be affected. Though we do not know the effect of climate change on the tropical regions, we cannot claim that there will be no effects. The passage does not give us sufficient information to make that claim. Therefore, we can rule out options B and D.

Option C states that a compact layer of wool is warmer than a similarly compact layer of goose down. Again, the passage does not provide us with sufficient information to substantiate this claim. We do not have sufficient details to compare 2 different materials. Therefore, option C can be ruled out as well.

Option A talks about ripple effect. The entire passage is about how the effects of climate change are interrelated. Ripple effect also discusses the same. Therefore, option A is the right answer.

Question 12

In paragraph 1, the author uses blankets as a device to

A evoke the bitter cold of winter in the minds of readers.

B explain how blankets work to keep us warm.

C draw an analogy between blankets and the snow pack.

D alert readers to the fatal effects of excessive exposure to the cold.

Answer: C

Explanation:
In the passage, author uses the example to explain how having some spaces between layers increases the insulating property. He then uses the same logic to explain the effects of increase in density of snow on subnivium. Therefore, the author uses the example to draw an analogy. Therefore, option C is the right answer.

Instructions

The passage below is accompanied by a set of six questions. Choose the best answer to each question.

The end of the age of the internal combustion engine is in sight. There are small signs everywhere: the shift to hybrid vehicles is already under way among manufacturers. Volvo has announced it will make no purely petrol-engined cars after 2019...and Tesla has just started selling its first electric car aimed squarely at the middle classes: the Tesla 3 sells for $35,000 in the US, and 400,000 people have put down a small, refundable deposit towards one. Several thousand have already taken delivery, and the company hopes to sell half a million more next year. This is a remarkable figure for a machine with a fairly short range and a very limited number of specialised charging stations.

Some of it reflects the remarkable abilities of Elon Musk, the company's founder, as a salesman, engineer, and a man able to get the most out his factory workers and the governments he deals with...Mr Musk is selling a dream that the world wants to believe in. This last may be the most important factor in the story. The private car is...a device of immense practical help and economic significance, but at the same time a theatre for myths of unattainable self-fulfilment. The one thing you will never see in a car advertisement is traffic, even though that is the element in which drivers spend their lives. Every single driver in a traffic jam is trying to escape from it, yet it is the inevitable consequence of mass car ownership.

The sleek and swift electric car is at one level merely the most contemporary fantasy of autonomy and power. But it might also disrupt our exterior landscapes nearly as much as the fossil fuel-engined car did in the last century. Electrical cars would of course pollute far less than fossil fuel-driven ones; instead of oil reserves, the rarest materials for batteries would make undeserving despots and their dynasties fantastically rich. Petrol stations would disappear. The air in cities would once more be breathable and their streets as quiet as those of Venice. This isn't an unmixed good. Cars that were as silent as bicycles would still be as dangerous as they are now to anyone

Downloaded from cracku.in

they hit without audible warning.

The dream goes further than that. The electric cars of the future will be so thoroughly equipped with sensors and reaction mechanisms that they will never hit anyone. Just as brakes don't let you skid today, the steering wheel of tomorrow will swerve you away from danger before you have even noticed it...

This is where the fantasy of autonomy comes full circle. The logical outcome of cars which need no driver is that they will become cars which need no owner either. Instead, they will work as taxis do, summoned at will but only for the journeys we actually need. This the future towards which Uber...is working. The ultimate development of the private car will be to reinvent public transport. Traffic jams will be abolished only when the private car becomes a public utility. What then will happen to our fantasies of independence? We' ll all have to take to electrically powered bicycles.

Question 13

Which of the following statements best reflects the author's argument?

A Hybrid and electric vehicles signal the end of the age of internal combustion engines.

B Elon Musk is a remarkably gifted salesman.

C The private car represents an unattainable myth of independence.

D The future Uber car will be environmentally friendlier than even the Tesla.

Answer: C

Explanation:
The main argument around which the passage revolves can be referred from following statemenst made by the author "...The private car is...a device of immense practical ... but at the same time a theatre for myths of unattainable self-fulfilment... ". In the later part, the author substanitiates this argument. Hence, option C, which states the same, must be the right answer.

Free CAT Exam Preparation App

Question 14

The author points out all of the following about electric cars EXCEPT

A Their reliance on rare materials for batteries will support despotic rule.

B They will reduce air and noise pollution.

C They will not decrease the number of traffic jams.

D They will ultimately undermine rather than further driver autonomy.

Answer: D

Explanation:
Refer to the following lines, " ...the rarest materials for batteries would make undeserving despots and their dynasties fantastically rich..." Thus, the author states that relying on rare materials will support despotic rule. Hence, option A is correct and can be eliminated.

Refer to the following lines, "...The air in cities would once more be breathable and their streets as quiet as .. Cars that were as silent as bicycles ...". Hence, option B is correct and can be eliminated.

Refer to the following lines, "...traffic jam is trying to escape from it, yet it is the inevitable consequence of mass car ownership..." Hence, the author points out that the problem of traffic jam which persists with electric car as it is a consequence of mass car ownership. Hence, option C is correct and can be eliminated.

Option D, which states that electric cars will undermine the driver autonomy, cannot be inferred from the passage. Hence, option D is the right choice.

Question 15

According to the author, the main reason for Tesla's remarkable sales is that

Downloaded from cracku.in

A in the long run, the Tesla is more cost effective than fossil fuel-driven cars.

B the US government has announced a tax subsidy for Tesla buyers.

C III the company is rapidly upscaling the number of specialised charging stations for customer convenience.

D people believe in the autonomy represented by private cars.

Answer: D

Explanation:
Refer to following lines, "...Mr Musk is selling a dream that the world ...This last may be the most important factor in the story. The private car..". Since people believe in the autonomy represented by private cars, Tesla had remarkable sales.

Option A is nowhere stated as the reason for high sales for Tesla. Hence, it can be eliminated.

Nowhere in the passage has the author mentioned about tax subsidy to Tesla buyers. Hence, option B can be eliminated.

The author states that there are limited number of specialised charging stations. But the author doesn't state that there will be significant increase in charging stations rapidly which would increase the sales. Hence, option C can be eliminated.

Option D correctly highlights the main reason for Tesla's remarkable sales. Hence, option D is the right choice.

Question 16

The author comes to the conclusion that

A car drivers will no longer own cars but will have to use public transport.

B cars will be controlled by technology that is more efficient than car drivers.

C car drivers dream of autonomy but the future may be public transport.

D electrically powered bicycles are the only way to achieve autonomy in transportation.

Answer: C

Explanation:
Refer to the following lines, "...Traffic jams will be abolished only when the private car becomes a public utility...". According to the author the fantasy of autonomy comes full circle. Thus the author states that car drivers want autonomy but public transport will be the future as only then the traffic problem will be solved.

Option A, which states that car drivers will no longer own cars, is too extreme and can be ruled out.

Option B specifies something that is out of the scope of the paragraph. Hence, option B is incorrect.

Option C completely reflects what the author says in the end. Hence, it is the right choice.

Option D is again too extreme and cannot be found in the passage. Also, the author mentions electric bicycles just to provide an illustration. Hence,it can be eliminated.

Hence, option C is the right answer.

CAT Formulas PDF [Download Now]

Question 17

In paragraphs 5 and 6, the author provides the example of Uber to argue that

A in the future, electric cars will be equipped with mechanisms that prevent collisions.

B in the future, traffic jams will not exist.

C in the future, the private car will be transformed into a form of public transport.

D in the future, Uber rides will outstrip Tesla sales.

Downloaded from cracku.in

Answer: C

Explanation:
In paragraph 5 and 6 the author states that instead of cars having owners they'll work as taxis do, call the taxis at will and use only for journey which we actually need. According to the author this is the future towards which Uber is working.

Option A, which states that electric cars will have mechanisms to prevent collisions, is out of context. Hence, it is incorrect and can be eliminated.

Option B, which states that future will definitely have no trafiic jams, is incorrect. Hence, option B can be eliminated.

Option C captures the points which we discussed. Hence, option C is the right answer.

The passage doesn't give any comparison about Uber rides and Tesla sales. Hence, option D is incorrect and can be eliminated.

Question 18

In paragraph 6, the author mentions electrically powered bicycles to argue that

A if Elon Musk were a true visionary, he would invest funds in developing electric bicycles.

B our fantasies of autonomy might unexpectedly require us to consider electric bicycles.

C in terms of environmental friendliness and safety, electric bicycles rather than electric cars are the future.

D electric buses are the best form of public transport.

Answer: B

Explanation:
According to the author we'll have no traffic jams only when cars become public utility. And, for us(people) to have independence, we'll have to start using electrically powered bicycles. Hence, option B, which states this, is the right answer.

Option A is nowhere mentioned in the passage. Hence, can be eliminated.

Author doesn't give any comparison, as mentioned in option C, between electric powered bicycle and electric cars. Hence, option C can be eliminated.

The author nowhere mentions that electric buses are the best form of public transport. Hence, option D can be eliminated.

Hence, option B is the right choice.

Instructions

The passage below is accompanied by a set of three questions. Choose the best answer to each question.

Typewriters are the epitome of a technology that has been comprehensively rendered obsolete by the digital age. The ink comes off the ribbon, they weigh a ton, and second thoughts are a disaster. But they are also personal, portable and, above all, private. Type a document and lock it away and more or less the only way anyone else can get it is if you give it to them. That is why the Russians have decided to go back to typewriters in some government offices, and why in the US, some departments have never abandoned them. Yet it is not just their resistance to algorithms and secret surveillance that keeps typewriter production lines — well one, at least — in business (the last British one closed a year ago). Nor is it only the nostalgic appeal of the metal body and the stout well-defined keys that make them popular on eBay. A typewriter demands something particular: attentiveness. By the time the paper is loaded, the ribbon tightened, the carriage returned, the spacing and the margins set, there's a big premium on hitting the right key. That means sorting out ideas, pulling together a kind of order and organising details before actually striking off. There can be no thinking on screen with a typewriter. Nor are there any easy distractions. No online shopping. No urgent emails. No Twitter. No need even for electricity — perfect for writing in a remote hideaway. The thinking process is accompanied by the encouraging clack of keys, and the ratchet of the carriage return. Ping!

Question 19

Which one of the following best describes what the passage is trying to do?

A It describes why people continue to use typewriters even in the digital age.

B It argues that typewriters will continue to be used even though they are an obsolete technology.

C It highlights the personal benefits of using typewriters.

D It shows that computers offer fewer options than typewriters.

Downloaded from cracku.in

Answer: A

Explanation:
The passage starts by introducing typewriters. The author later states that some goverment offices in Russia are going back to typewriters and that in the US some offices still use them. The author then goes on to give reasons for the same by highlighting positive aspects of the typewriter.

Option A correctly describes what the passage is trying to do. Hence, it is the right choice.

The author doesn't state that use of typewriters will be perennial. Hence, it can be eliminated.

The main aim of the passage is not to highlight personal benefit. Hence, it can be eliminated.

Option D is out of scope as the author nowhere states or highlights that computers offer less options than typewriters. Hence, it can be eliminated.

Hence, option A is the right answer.

Top-500 Free CAT Questions (With Solutions)

Question 20

According to the passage, some governments still use typewriters because:

A they do not want to abandon old technologies that may be useful in the future.

B they want to ensure that typewriter production lines remain in business.

C they like the nostalgic appeal of typewriter.

D they can control who reads the document.

Answer: D

Explanation:
Refer to the sentence, " ... the only way anyone else can get it is if you give it to them. That is why the Russians have decided to go back to typewriters in some government offices..." Hence, the government uses typewriters to control who views the document as the only way someone can read the document is by physically accessing it to them. Option D, which highlights this, is the right answer.

Question 21

The writer praises typewriters for all the following reasons EXCEPT

A Unlike computers, they can only be used for typing.

B You cannot revise what you have typed on a typewriter.

C Typewriters are noisier than computers.

D Typewriters are messier to use than computers.

Answer: D

Explanation:
The author states that, "..Nor are there any easy distractions...". Hence, the only thing one can do using typewriter is write, unlike computers. Hence, option A is correct.

Refer to following lines "... there's a big premium on hitting the right key...". Thus, there's premium attached on hitting right keys because as you cannot revise what you've typed on the typewriter. Hence, option B is correct.

Refer to following lines "...thinking process is accompanied by the encouraging clack of keys...". Hence, typewriters are noisier than computers. So, option C is correct.

Nowhere in the passage does the author state or highlight that typewriters are messier than the computers. Hence, option D is not the reason why the author praises typewriters.

Thus, option D is the right choice.

Downloaded from cracku.in

Instructions

The passage below is accompanied by a set of three questions. Choose the best answer to each question.

Despite their fierce reputation, Vikings may not have always been the plunderers and pillagers popular culture imagines them to be. In fact, they got their start trading in northern European markets, researchers suggest.

Combs carved from animal antlers, as well as comb manufacturing waste and raw antler material has turned up at three archaeological sites in Denmark, including a medieval marketplace in the city of Ribe. A team of researchers from Denmark and the U.K. hoped to identify the species of animal to which the antlers once belonged by analyzing collagen proteins in the samples and comparing them across the animal kingdom, Laura Geggel reports for LiveScience. Somewhat surprisingly, molecular analysis of the artifacts revealed that some combs and other material had been carved from reindeer antlers.... Given that reindeer (Rangifer tarandus) don't live in Denmark, the researchers posit that it arrived on Viking ships from Norway. Antler craftsmanship, in the form of decorative combs, was part of Viking culture. Such combs served as symbols of good health, Geggel writes. The fact that the animals shed their antlers also made them easy to collect from the large herds that inhabited Norway.

Since the artifacts were found in marketplace areas at each site it's more likely that the Norsemen came to trade rather than pillage. Most of the artifacts also date to the 780s, but some are as old as 725. That predates the beginning of Viking raids on Great Britain by about 70 years. (Traditionally, the so-called "Viking Age" began with these raids in 793 and ended with the Norman conquest of Great Britain in l066.) Archaeologists had suspected that the Vikings had experience with long maritime voyages [that] might have preceded their raiding days. Beyond Norway, these combs would have been a popular industry in Scandinavia as wela: It' s possible that the antler combs represent a larger trade network, where the Norsemen supplied raw material to craftsmen in Denmark and elsewhere.

Question 22

The primary purpose of the passage is:

A to explain the presence of reindeer antler combs in Denmark.

B to contradict the widely-accepted beginning date for the Viking Age in Britain, and propose an alternate one.

C to challenge the popular perception of Vikings as raiders by using evidence that suggests their early trade relations with Europe.

D to argue that besides being violent pillagers„Vikings were also skilled craftsmen and efficient traders.

Answer: C

Explanation:
The passage revolves around how vikings did not start out as pillagers but as traders. The intention of the author seems to dispel the notion that the Vikings were pillagers. The combs have been used just as an illustration to prove the author's hypothesis. Therefore, option A can be ruled out.

Option B states that the purpose was to change the period of Viking age. However, the passage does not hint any such intention. The author cites that the combs had made their way to Britain before the Viking age to substantiate the fact that Vikings were traders before they became pillagers.
Therefore, we can rule out option B too.

Option D states that despite being pillagers, Vikings were efficient traders and craftsmen. However, the passage talks about a period prior to which Vikings turned pillagers. Therefore, we can eliminate option D too.

Option C states that the purpose of the passage is to dispel the notion that Vikings were pillagers. This seems the most appropriate option as the passage tries to establish the fact that Vikings started out as traders. Therefore, option C is the right answer.

Free CAT Study Material

Question 23

The evidence - "Most of the artifacts also date to the 780s, but some are as old as 725" — has been used in the passage to argue that:

A the beginning date of the Viking Age should be changed from 793 to 725.

B the Viking raids started as early as 725.

Downloaded from cracku.in

C some of the antler artifacts found in Denmark and Great Britain could have come from Scandinavia.

D the Vikings' trade relations with Europe pre-dates the Viking raids.

Answer: D

Explanation:
The author mentions the statement to imply that the Vikings had trade relations with the British before the Viking age. The Viking age started in 793, whereas the artifacts predate this period. Therefore, the intention of the line "Most of the artifacts also date to the 780s, but some are as old as 725" is to emphasize that Vikings had trade relations. Therefore, option D is the right answer.

Question 24

All of the following hold true for Vikings EXCEPT

A Vikings brought reindeer from Norway to Denmark for trade purposes.

B Before becoming the raiders of northern Europe, Vikings had trade relations with European nations.

C Antler combs, regarded by the Vikings as a symbol of good health, were part of the Viking culture.

D Vikings, once upon a time, had trade relations with Denmark and Scandinavia.

Answer: A

Explanation:
In the passage, it has been mentioned that "Such combs served as symbols of good health, Geggel writes" . Therefore, we can infer option C and hence, it can be eliminated.
Option D states that "Vikings, once upon a time, had trade relations with Denmark and Scandinavia". The last paragraph mentions that "Beyond Norway, these combs would have been a popular industry in Scandinavia as well. It's possible that the antler combs represent a larger trade network, where the Norsemen supplied raw material to craftsmen in Denmark and elsewhere". Therefore, we can rule out option D too.
Option B states that the Vikings had trade relations with Northern Europe. This is the very theme of the passage. Hence, we can eliminate option B too.

Option A states that "Vikings brought reindeer from Norway to Denmark for trade purposes". However, the passage only mentions that they brought the combs - not the Reindeers itself. Therefore, option A is the right answer.

Instructions
For the following questions answer them individually

Question 25

The passage given below is followed by four summaries. Choose the option that best captures the author' s position.
North American walnut sphinx moth caterpillars (Amorpha juglandis) look like easy meals for birds, but they have a trick up their sleeves — they produce whistles that sound like bird alarm calls, scaring potential predators away. At first, scientists suspected birds were simply startled by the loud noise. But a new study suggests a more sophisticated mechanism: the caterpillar's whistle appears to mimic a bird alarm call, sending avian predators scrambling for cover. When pecked by a bird, the caterpillars whistle by compressing their bodies like an accordion and forcing air out through specialized holes in their sides. The whistles are impressively loud — they have been measured at over 80 dB from 5 cm away from the caterpillar — considering they are made by a two-inch long insect.

A North American walnut sphinx moth caterpillars will whistle periodically to ward off predator birds - they have a specialized vocal tract that helps them whistle.

B North American walnut sphinx moth caterpillars can whistle very loudly; the loudness of their whistles is shocking as they are very small insects.

C The North American walnut sphinx moth caterpillars, in a case of acoustic deception, produce whistles that mimic bird alarm calls to defend themselves.

D North American. walnut sphinx moth caterpillars, in. a case of deception and camouflage, produce whistles that mimic bird alarm calls to defend themselves.

Answer: C

Downloaded from cracku.in

Explanation:
According to the paragraph, the North American walnut sphinx moth caterpillars produce whistles which are extremely loud considering their size. These whistles appear to mimic bird(predator) alarm calls which scares them to look for cover. Thus, these sounds act as acoustic deception and help the insect to defend themselves against predators.

Option A mentions about vocal tracts which is out of scope. Hence, it can be eliminated.

Option B though correct, fails to mention the use of sound to defend against the predators. Hence, it can be eliminated.

Option C captures all the main points and hence is right choice.

Option D mentions 'camouflage' which is also out of context. Hence, it can be eliminated.

Hence, option C is the right answer.

Daily Free CAT Practice Tests

Question 26

The passage given below is followed by four summaries. Choose the option that best captures the author's position.

Both Socrates and Bacon were very good at asking useful questions. In fact, Socrates is largely credited with coming up with a way of asking questions, 'the Socratic method,' which itself is at the core of the 'scientific method,' popularised by Bacon. The Socratic method disproves arguments by finding exceptions to them, and can therefore lead your opponent to a point where they admit something that contradicts their original position. In common with Socrates, Bacon stressed it was as important to disprove a theory as it was to prove one — and real-world observation and experimentation were key to achieving both aims. Bacon also saw science as a collaborative affair, with scientists working together, challenging each other.

A Both Socrates and Bacon advocated clever questioning of the opponents to disprove their arguments and theories.

B Both Socrates and Bacon advocated challenging arguments and theories by observation and experimentation.

C Both Socrates and Bacon advocated confirming arguments and theories by finding exceptions.

D Both Socrates and Bacon advocated examining arguments and theories from both sides to prove them.

Answer: D

Explanation:
According to the paragraph, Socrates and Bacon were good at asking questions. The Socratic method works in a way by finding exceptions to the arguments of the opponent, which makes the opponent to agree on something that contradicts their original position. In a similar way, Bacon stressed that it was important to disprove theory as it is to prove it. Thus both Socrates and Bacon stressed on examining arguments from both ends - to prove as well as disprove.

Option A, which speaks only about disproving of arguments, can be eliminated.

Option B talks only about examining and observation. Hence, it can be eliminated.

Option C talks only about confirming of arguments and not the other way. Hence, it can be eliminated.

Option D captures the main points which we discussed earlier.

Hence, option D is the right answer.

Question 27

The passage given below is followed by four summaries. Choose the option that best captures the author' s position.
A fundamental property of language is that it is slippery and messy and more liquid than solid, a gelatinous mass that changes shape to fit. As Wittgenstein would remind us, "usage has no sharp boundary." Oftentimes, the only way to determine the meaning of a word is to examine how it is used. This insight is often described as the "meaning is use" doctrine. There are differences between the "meaning is use" doctrine and a dictionary-first theory of meaning. "The dictionary's careful fixing of words to definitions, like butterflies pinned under glass, can suggest that this is how language works. The definitions can seem to ensure and fix the meaning of words, just as the gold standard can back a country's currency." What Wittgenstein found in the circulation of ordinary language, however, was a free-floating currency of meaning. The value of each word arises out of the exchange. The lexicographer abstracts a meaning from that exchange, which is then set within the conventions of the dictionary definition.

A Dictionary definitions are like 'gold standards' — artificial, theoretical and dogmatic. Actual meaning of words is their free-exchange value.

Downloaded from cracku.in

B Language is already slippery; given this, accounting for 'meaning in use' will only exasperate the problem. That is why lexicographers 'fix' meanings.

C Meaning is dynamic; definitions are static. The 'meaning in use' theory helps us understand that definitions of words are culled from their meaning in exchange and use and not vice versa.

D The meaning of words in dictionaries is clear, fixed and less dangerous and ambiguous than the meaning that arises when words are exchanged between people.

Answer: C

Explanation:
According to the paragraph, language is like a gelatinous mass that changes shape to fit. Also, many times the only way to find meaning of word is to examine how it is used. It is stated that definitions are fixed for the word by dictionary.Wittgenstein found that circulation of ordinary language was a free-floating currency of meaning. So the meanings are dynamic. Thus, the value of word arises from the exchange and then the lexicographer abstracts meaning from that exchange. Thus, definitions are picked up from the meaning in use.

Option A, which states that definitions are like dogmatic, cannot be found in the paragraph. Hence, it can be eliminated.

The paragraph doesn't talk about why lexicographers fix meanings. Hence, option B can be eliminated.

Option C covers all the main points. Hence, it is the right choice.

The purpose of the passage is not to compare meaning of words in dictionaries with meaning which arises from exchange. Hence, option D can be eliminated.

Hence, option C is the right choice.

Question 28

The five sentences labelled (1, 2, 3, 4, 5) given in this question, when properly sequenced, form a coherent paragraph. Each sentence is labelled with a number. Decide on the proper order for the sentences and key in this sequence of FIVE NUMBERS as your answer.

1: The implications of retelling of Indian stories, hence, takes on new meaning in a modern India.
2. The stories we tell reflect the world around us.
3. We cannot help but retell the stories that we value — after all, they are never quite right for us — in our time.

4. And even if we manage to get them quite right, they are only right for us — other people living around us will have different reasons for telling similar stories.

5. As soon as we capture a story, the world we were trying to capture has changed.

Answer:25341

Explanation:
Sentence 2, which introduces the topic of what stories tell, must be the starting sentence. Sentence 5 elaborates on sentence 2. Hence sentence 5 logically follows sentence 2. According to the sentence 3, the stories we retell are never quite right for us. Sentence 4 elaborates on what if we get the stories quite right. Hence, 3-4 forms a pair which must come after sentence 5. Sentence 1 which concludes the topics of discussion must be the ending sentence. Hence, 25341 is the right answer.

CAT Syllabus (Download PDF)

Question 29

The five sentences labelled (1, 2, 3, 4, 5) given in this question, when properly sequenced, form a coherent paragraph. Each sentence is labelled with a number. Decide on the proper order for the sentences and key in this sequence of FIVE NUMBERS as your answer.

1. Before plants can take life from atmosphere, nitrogen must undergo transformations similar to ones that food undergoes in our digestive machinery.
2. In its aerial form nitrogen is insoluble, unusable and is in need of transformation.
3. Lightning starts the series of chemical reactions that need to happen to nitrogen, ultimately helping it nourish our earth.
4. Nitrogen — an essential food for plants — is an abundant resource, with about 22 million tons of it floating over each square mile of earth.
5. One of the most dramatic examples in nature of ill wind that blows goodness is lightning.

Answer:53421

Downloaded from cracku.in

Explanation:
On closely reading the sentences, we see that the topic of discussion is how chemical reactions started by lightning affects nitrogen in the air which ultimately help nourish the earth. Hence, sentence 5 which introduces lightning to us must be the starting sentence. Sentence 3 further elaborates on chemical reactions, started by lightning, which affects nitrogen. Hence, sentence 3 logically follows sentence 5. Sentence 4 states how nitrogen helps in nourishing the earth. Hence, sentence 4 must follow sentence 3. Sentence 2 states why in its natural form nitrogen is unusable and sentence 1 further elaborates on why nitrogen must undergo transformation for plants to use it. Hence sentences 2 and 1 form a pair which must follow sentence 4. Hence, the correct sequence 53421.

Question 30

The five sentences (labelled 1, 2, 3, 4, 5) given in this question, when properly sequenced, form a coherent paragraph. Each sentence is labelled with a number. Decide on the proper order for the sentences and key in this sequence of five numbers as your answer.
1. This has huge implications for the health care system as it operates today, where depleted resources and time lead to patients rotating in and out of doctor's offices, oftentimes receiving minimal care or concern (what is commonly referred to as "bed side manner") from doctors.
2. The placebo effect is when an individual's medical condition or pain shows signs of improvement based on a fake intervention that has been presented to them as a real one and used to be regularly dismissed by researchers as a psychological effect.
3. The placebo effect is not solely based on believing in treatment, however, as the clinical setting in which treatments are administered is also paramount.
4. That the mind has the power to trigger biochemical changes because the individual believes that a given drug or intervention will be effective could empower chronic patients through the notion of our bodies' capacity for self-healing.
5. Placebo effects are now studied not just as foils for "real" interventions but as a potential portal into the self-healing powers of the body.

Answer:25431

Explanation:
On closely reading the sentences, we can see that the passage is about placebo effect. Sentence 2, which introduces the placebo effect, must be the starting sentence. Sentence 5 states that placebo effect are now not just studied for real interventions, as stated in sentence 2, but as potential portal into self healing power. Hence, sentence 5 logically follows sentence 2. Sentence 4 which elaborates on self healing must follow sentence 5. Sentence 3 makes a point that apart from the belief in the treatment, the clinical setting also has a role to play. Sentence 1 elaborates on this. Hence, 31 is a pair which must follow sentence 4. Thus, the correct order is 25431.

Question 31

The five sentences (labelled 1, 2, 3, 4, 5) given in this question, when properly sequenced, form a coherent paragraph. Each sentence is labelled with a number. Decide on the proper order for the sentences and key in this sequence of five numbers as your answer.
1. Johnson treated English very practically, as a living language, with many different shades of meaning and adopted his definitions on the principle of English common law — according to precedent.
2. Masking a profound inner torment, Johnson found solace in compiling the words of a language that was, in its coarse complexity and comprehensive genius, the precise analogue of his character.
3. Samuel Johnson was a pioneer who raised common sense to heights of genius, and a man of robust popular instincts whose watchwords were clarity, precision and simplicity.
4. The 18th century English reader, in the new world of global trade and global warfare, needed a dictionary with authoritative acts of definition of words of a language that was becoming seeded throughout the first British empire by a vigorous and practical champion.
5. The Johnson who challenged Bishop Berkeley's solipsist theory of the nonexistence of matter by kicking a large stone ("I refute it thus") is the same Johnson for whom language must have a daily practical use.

Answer:43512

Explanation:
Sentence 4 should be the opening sentence since it talks about the need for a dictionary in the 18th century. The other 4 statements talk about Samuel Johnson.
3 must follow 4 since it introduces the subject, Samuel Johnson. Only sentence 3 contains the full name of Samuel Johnson.
3 should be followed by 5 since it describes Johnson's character. 5 plays the role of a general introduction and hence, it should be placed before any specific detail regarding Johnson's contribution to the dictionary is introduced.
Out of sentences 1 and 2, 1 should precede 2 since it establishes that Johnson worked on English and sentence 2 explains the innate connection between Johnson and the language (English).
43512 is the correct order.

Free Videos for CAT Preparation

Downloaded from cracku.in

Question 32

Five sentences related to a topic are given below. Four of them can be put together to form a meaningful and coherent short paragraph. Identify the odd one out.
1. Although we are born with the gift of language, research shows that we are surprisingly unskilled when it comes to communicating with others.
2. We must carefully orchestrate our speech if we want to achieve our goals and bring our dreams to fruition.
3. We often choose our words without thought, oblivious of the emotional effects they can have on others.
4. We talk more than we need to, ignoring the effect we are having on those listening to us.
5. We listen poorly, without realizing it, and we often fail to pay attention to the subtle meanings conveyed by facial expressions, body gestures, and the tone and cadence of our voice.

Answer:2

Explanation:
The paragraph is about how inefficient we are when it comes to usage of language. Sentence 2 stands out as an imperative or instructive statement whereas the other statements simply elaborate on the point that we are unskilled at language usage. Therefore, option 2 is the odd sentence.

Question 33

Five sentences related to a topic are given below. Four of them can be put together to form a meaningful and coherent short paragraph. Identify the odd one out.
1: Over the past fortnight, one of its finest champions managed to pull off a similar impression.
2. Wimbledon's greatest illusion is the sense of timelessness it evokes.
3. At 35 years and 342 days, Roger Federer became the oldest man to win the singles title in the Open Era — a full 14 years after he first claimed the title as a scruffy, pony-tailed upstart.
4. Once he had survived the opening week, the second week witnessed the range of a rested Federer's genius.
5. Given that his method isn't reliant on explosive athleticism or muscular ball-striking, both vulnerable to decay, there is cause to believe that Federer will continue to enchant for a while longer.

Answer:4

Explanation:
The paragraph is about the timelessness of the Wimbledon and Roger Federer. Sentences 1, 2 and 3 are clearly the part of the paragraph.
Wimbledon - one of its finest champion - Roger Federer
Now, sentences 4 and 5 are close. Sentence 4 talks about a specific event. Whereas, sentence 5 is inline with the idea of timelessness and hence, can be used as the concluding sentence of the paragraph. Moreover, sentence 4 appears hanging (Missing some previous statement). Therefore, sentence 4 is the odd one out.

Question 34

Five sentences related to a topic are given below. Four of them can be put together to form a meaningful and coherent short paragraph. Identify the odd one out.

1. Those geometric symbols and aerodynamic swooshes are more than just skin deep.
2. The Commonwealth Bank logo — a yellow diamond, with a black chunk sliced out in one corner — is so recognisable that the bank doesn't even use its full name in its advertising.
3. It's not just logos with hidden shapes; sometimes brands will have meanings or stories within them that are deliberately vague or lost in time, urging you to delve deeper to solve the riddle.
4. Graphic designers embed cryptic references because it adds a story to the brand; they want people to spend more time with a brand and have that idea that they are an insider if they can understand the hidden message.
5. But the CommBank logo has more to it than meets the eye, as squirrelled away in that diamond is the Southern Cross constellation.

Answer:1

Explanation:
After reading all the sentences, we know that the paragraph is talking about the logos and brands and the purpose behind them.
Statement 2 is the opening sentence which tells us about the Commonwealth Bank's logo. Statement 5 provides more information about the logo, mentioned in statement 2, that there is more to what is visible to eyes about the Bank's logo. Statement 3 gives another insight that it's not only logos, but brand names are also created with hidden meanings. Statement 4 provides the reasoning behind passing subtle messages through brands and logos. Thus, 2534 forms a meaningful paragraph.
Statement 1 describes something as geometric symbols and aerodynamic swooshes which does not connect well with the other four sentences. Thus, statement 1 does not fit in the paragraph.
Hence, option 1 is the correct answer.

Downloaded from cracku.in

DILR

Instructions

Funky Pizzeria was required to supply pizzas to three different parties. The total number of pizzas it had to deliver was 800, 70% of which were to be delivered to Party 3 and the rest equally divided between Party 1 and Party 2.

Pizzas could be of Thin Crust (T) or Deep Dish (D) variety and come in either Normal Cheese (NC) or Extra Cheese (EC) versions. Hence, there are four types of pizzas: T-NC, T-EC, D-NC and D-EC. Partial information about proportions of T and NC pizzas ordered by the three parties is given below:

	Thin crust (T)	Normal cheese (NC)
Party 1	0.6	
Party 2	0.55	0.3
Party 3		0.65
Total	0.375	0.52

Question 35

How many Thin Crust pizzas were to be delivered to Party 3?

A 398

B 162

C 96

D 364

Answer: B

Explanation:

We are given that Party 3 received 70% of total pizzas,therefore, number of pizzas received by Party 3 = $\frac{70}{100} \times 800$ = 560

Remaining 240 pizzas are equally divided among party 1 and party 2 hence we can say that each of Party 1 and Party 2 received 120 pizzas.

We know that all of the pizza can be classified into a total of 4 types. Hence, on drawing a table which can accommodate all of the cases:

	Thin Crust (T)			Deep Dish (D)		
	T - NC	T - EC	Total	D - NC	D - EC	Total
Party 1 **(120)**						
Party 2 **(120)**						
Party 3 **(560)**						
Total **(800)**						

Total number of Thin Crust pizzas = 0.375*800 = 300. Therefore, total number of Deep Dish pizzas = 800 - 300 = 500.

Out of 120 pizzas that Party 1 received, 60% were of Thin Crust type hence, total number of Thin Crust pizza received by Party 1 = 0.6*120 = 72. Consequently Party 1, must have received 48 Deep Dish type pizzas.

Out of 120 pizzas that Party 2 received, 55% were of Thin Crust type hence, total number of Thin Crust pizza received by Party 2 = 0.55*120 = 66. Consequently Party 1, must have received 54 Deep Dish type pizzas.

Therefore, total number of Thin Crust pizzas ordered by Party 3 = Total Thin Crust pizzas ordered - Thin Crust pizzas ordered by Party 1 - Thin Crust pizzas ordered by Party 2

$\Rightarrow$ 300 - 72 - 66 = 162

Hence, option B is the correct answer.

Downloaded from cracku.in

Get MBA Exam Updates: Whatsapp "CAT" to 7661025559

Question 36

How many Normal Cheese pizzas were required to be delivered to Party 1?

A 104

B 84

C 16

D 196

Answer: C

Explanation:

We are given that Party 3 received 70% of total pizzas,therefore, number of pizzas received by Party 3 = $\frac{70}{100} \times 800$ = 560

Remaining 240 pizzas are equally divided among party 1 and party 2 hence we can say that each of Party 1 and Party 2 received 120 pizzas.

We know that all of the pizza can be classified into a total of 4 types. Hence, on drawing a table which can accommodate all of the cases:

	Thin Crust (T)			Deep Dish (D)		
	T - NC	T - EC	Total	D - NC	D - EC	Total
Party 1 **(120)**						
Party 2 **(120)**						
Party 3 **(560)**						
Total **(600)**						

Total number of Thin Crust pizzas = 0.375*800 = 300. Therefore, total number of Deep Dish pizzas = 800 - 300 = 500.

Out of 120 pizzas that Party 1 received, 60% were of Thin Crust type hence, total number of Thin Crust pizza received by Party 1 = 0.6*120 = 72. Consequently Party 1, must have received 42 Deep Dish type pizzas.

Out of 120 pizzas that Party 2 received, 55% were of Thin Crust type hence, total number of Thin Crust pizza received by Party 2 = 0.55*120 = 66. Consequently Party 1, must have received 54 Deep Dish type pizzas.

Therefore, total number of Thin Crust pizzas ordered by Party 3 = Total Thin Crust pizzas ordered - Thin Crust pizzas ordered by Party 1 - Thin Crust pizzas ordered by Party 2

$\Rightarrow$ 300 - 72 - 66 = 162

Hence number of Deep Dish type of pizzas order by Party 3 = 560 - 162 = 398

	Thin Crust (T)			Deep Dish (D)		
	T - NC	T - EC	Total	D - NC	D - EC	Total
Party 1 **(120)**			**72**			**48**
Party 2 **(120)**			**66**			**54**
Party 3 **(560)**			**162**			**398**
Total **(800)**			**300**			**500**

Total number of Normal Cheese pizzas require to be delivered = 0.52*800 = 416
Number of Normal Cheese pizzas require to be delivered to Party 2 = 0.3*120 = 36
Number of Normal Cheese pizzas require to be delivered to Party 3 = 0.65*560 = 364

Therefore, total number of Normal Cheese pizzas require to be delivered to Party 1 = Total Normal Cheese pizzas to be delivered - Normal Cheese pizzas require to be delivered to Party 2 - Normal Cheese pizzas require to be delivered to Party 3

$\Rightarrow$ 416 - 36 - 364 = 16

Hence, option C is the correct answer.

Downloaded from cracku.in

Question 37

For Party 2, if 50% of the Normal Cheese pizzas were of Thin Crust variety, what was the difference between the numbers of T-EC and D-EC pizzas to be delivered to Party 2?

A 18

B 12

C 30

D 24

Answer: B

Explanation:

We are given that Party 3 received 70% of total pizzas,therefore, number of pizzas received by Party 3 = $\frac{70}{100} \times 800$ = 560

Remaining 240 pizzas are equally divided among party 1 and party 2 hence we can say that each of Party 1 and Party 2 received 120 pizzas.

We know that all of the pizza can be classified into a total of 4 types. Hence, on drawing a table which can accommodate all of the cases:

	Thin Crust (T)			Deep Dish (D)		
	T - NC	T - EC	Total	D - NC	D - EC	Total
Party 1 **(120)**						
Party 2 **(120)**						
Party 3 **(560)**						
Total **(600)**						

Total number of Thin Crust pizzas = 0.375*800 = 300. Therefore, total number of Deep Dish pizzas = 800 - 300 = 500.

Out of 120 pizzas that Party 1 received, 60% were of Thin Crust type hence, total number of Thin Crust pizza received by Party 1 = 0.6*120 = 72. Consequently Party 1, must have received 42 Deep Dish type pizzas.

Out of 120 pizzas that Party 2 received, 55% were of Thin Crust type hence, total number of Thin Crust pizza received by Party 2 = 0.55*120 = 66. Consequently Party 1, must have received 54 Deep Dish type pizzas.

Therefore, total number of Thin Crust pizzas ordered by Party 3 = Total Thin Crust pizzas ordered - Thin Crust pizzas ordered by Party 1 - Thin Crust pizzas ordered by Party 2

$\Rightarrow$ 300 - 72 - 66 = 162

Hence number of Deep Dish type of pizzas order by Party 3 = 560 - 162 = 398

	Thin Crust (T)			Deep Dish (D)		
	T - NC	T - EC	Total	D - NC	D - EC	Total
Party 1 **(120)**			**72**			**48**
Party 2 **(120)**			**66**			**54**
Party 3 **(560)**			**162**			**398**
Total **(800)**			**300**			**500**

Number of Normal Cheese pizzas require to be delivered to Party 2 = 0.3*120 = 36
It is given that 50% of these Normal Cheese pizzas were of Thin Crust variety, then We can say that remaining 50% were of Deep Dish variety. We can find out each of 4 types of pizzas require to be delivered to Party 2.

	Thin Crust (T)			Deep Dish (D)		
	T - NC	T - EC	Total	D - NC	D - EC	Total
Party 1 **(120)**			**72**			**48**
Party 2 **(120)**	**18**	**48**	**66**	**18**	**36**	**54**
Party 3 **(560)**			**162**			**398**
Total **(800)**			**300**			**500**

Hence, the difference between the numbers of T-EC and D-EC pizzas to be delivered to Party 2 = 48 - 36 = 12

Downloaded from cracku.in

Therefore, option B is the correct answer.

Question 38

Suppose that a T-NC pizza cost as much as a D-NC pizza, but 3/5th of the price of a D-EC pizza.A D-EC pizza costs Rs. 50 more than a T-EC pizza, and the latter costs Rs. 500.
If 25% of the Normal Cheese pizzas delivered to Party 1 were of Deep Dish variety, what was the total bill for Party 1?

A Rs. 59480

B Rs. 59840

C Rs. 42520

D Rs. 45240

Answer: A

Explanation:

We are given that Party 3 received 70% of total pizzas,therefore, number of pizzas received by Party 3 = $\frac{70}{100} \times 800$ = 560

Remaining 240 pizzas are equally divided among party 1 and party 2 hence we can say that each of Party 1 and Party 2 received 120 pizzas.

We know that all of the pizza can be classified into a total of 4 types. Hence, on drawing a table which can accommodate all of the cases:

	Thin Crust (T)			Deep Dish (D)		
	T - NC	T - EC	Total	D - NC	D - EC	Total
Party 1 **(120)**						
Party 2 **(120)**						
Party 3 **(560)**						
Total **(600)**						

Total number of Thin Crust pizzas = 0.375*800 = 300. Therefore, total number of Deep Dish pizzas = 800 - 300 = 500.

Out of 120 pizzas that Party 1 received, 60% were of Thin Crust type hence, total number of Thin Crust pizza received by Party 1 = 0.6*120 = 72. Consequently Party 1, must have received 42 Deep Dish type pizzas.

Out of 120 pizzas that Party 2 received, 55% were of Thin Crust type hence, total number of Thin Crust pizza received by Party 2 = 0.55*120 = 66. Consequently Party 1, must have received 54 Deep Dish type pizzas.

Therefore, total number of Thin Crust pizzas ordered by Party 3 = Total Thin Crust pizzas ordered - Thin Crust pizzas ordered by Party 1 - Thin Crust pizzas ordered by Party 2

$\Rightarrow$ 300 - 72 - 66 = 162

Hence number of Deep Dish type of pizzas order by Party 3 = 560 - 162 = 398

	Thin Crust (T)			Deep Dish (D)		
	T - NC	T - EC	Total	D - NC	D - EC	Total
Party 1 **(120)**			**72**			**48**
Party 2 **(120)**			**66**			**54**
Party 3 **(560)**			**162**			**398**
Total **(800)**			**300**			**500**

Total number of Normal Cheese pizzas require to be delivered = 0.52*800 = 416
Number of Normal Cheese pizzas require to be delivered to Party 2 = 0.3*120 = 36
Number of Normal Cheese pizzas require to be delivered to Party 3 = 0.65*560 = 364
Therefore, total number of Normal Cheese pizzas require to be delivered to Party 1 = Total Normal Cheese pizzas to be delivered - Normal Cheese pizzas require to be delivered to Party 2 - Normal Cheese pizzas require to be delivered to Party 3

$\Rightarrow$ 416 - 36 - 364 = 16

It is given that 25% of these 16 Normal Cheese pizzas were of Deep Dish type, hence the number of D- NC type pizza require to be delivered to Party 1 = 0.25*16 = 4

Consequently, the number of T- NC type pizza require to be delivered to Party 1 = 16 - 4 = 12

Downloaded from cracku.in

We can find out each type of pizza that is required to be delivered to Party 1.

	Thin Crust (T)			Deep Dish (D)		
	T - NC	T - EC	Total	D - NC	D - EC	Total
Party 1 **(120)**	12	60	72	4	44	48
Party 2 **(120)**			66			54
Party 3 **(560)**			162			398
Total **(800)**			300			500

Cost Price of a T-EC pizza = Rs. 500

Cost Price of a D-EC pizza = Rs. 550

Cost Price of a T-NC pizza = $\frac{3}{5} \times 550$ = Rs. 330

Cost Price of a D-NC pizza = $\frac{3}{5} \times 550$ = Rs. 330

Therefore the total bill amount for Party 1 = 12*330 + 60*500 + 4*330 + 44*550 = Rs. 59480

Therefore, option A is the correct answer.

Important Verbal Ability Questions for CAT (Download PDF)

Instructions

There were seven elective courses - E1 to E7 - running in a specific term in a college. Each of the 300 students enrolled had chosen just one elective from among these seven. However, before the start of the term, E7 was withdrawn as the instructor concerned had left the college. The students who had opted for E7 were allowed to join any of the remaining electives. Also, the students who had chosen other electives were given one chance to change their choice. The table below captures the movement of the students from one elective to another during this process. Movement from one elective to the same elective simply means no movement. Some numbers in the table got accidentally erased; however, it is known that these were either 0 or 1.

		To Elective					
		E1	E2	E3	E4	E5	E6
From Elective	E1	9	5	10	1	4	2
	E2		34	8		2	2
	E3	2	6	25			2
	E4		3	2	14		4
	E5		5			30	
	E6		7	3		2	9
	E7	4	16	30	5	5	41

Further, the following are known:
1. Before the change process there were 6 more students in E1 than in E4, but after the reshuffle, the number of students in E4 was 3 more than that in E1.
2. The number of students in E2 increased by 30 after the change process.
3. Before the change process, E4 had 2 more students than E6, while E2 had 10 more students than E3.

Question 39

How many elective courses among E1 to E6 had a decrease in their enrollments after the change process?

A 4

B 1

C 2

D 3

Answer: C

Explanation:

Downloaded from cracku.in

From the table we can say that number of students who opted for E2 after reshuffle = 5 + 34 + 6 + 3 + 5 + 7 + 16 = 76.

It is given us that the number of students in E2 increased by 30 after the change process. Hence, we can say that the number of students who were enrolled in E2 before reshuffle = 76 - 30 = 46.

It is given that before the change process there were 10 more students in E2 than in E3. Therefore, the number of students who were enrolled in E3 before reshuffle = 46 - 10 = 36.

Number of students who moved from E1 to all other electives are known. Therefore, the number of students who were enrolled in E1 before reshuffle = 9 + 5 + 10 + 1 + 4 + 2 = 31.

It is given that before the change process there were 6 more students in E1 than in E4. Therefore, the number of students who were enrolled in E4 before reshuffle = 31 - 6 = 25.

Also, it is given that E4 had 2 more students than E6 before reshuffle. Therefore, the number of students who were enrolled in E6 before reshuffle = 25 - 2 = 23.

All the students from E7 moved to one of electives among E1 to E6.
Therefore, the number of students who were enrolled in E7 before reshuffle = 4 + 16 + 30 + 5 + 5 + 41 = 101.

Except E5 we know the number of students who were enrolled in all electives. We also know that there were total 300 students who opted for exactly 1 elective.

Hence, the the number of students who were enrolled in E7 before reshuffle = 300 - (46+36+31+25+23+101) = 38.

For each elective, the number of students who were enrolled before reshuffle will be same as sum of the number of students who moved from that elective to another elective including no movement cases.

		To Elective						
		E1	E2	E3	E4	E5	E6	Total
From Elective	E1	9	5	10	1	4	2	31
	E2		34	8		2	2	46
	E3	2	6	25			2	36
	E4		3	2	14		4	25
	E5		5			30		38
	E6		7	3		2	9	23
	E7	4	16	30	5	5	41	101

For elective E2,

Number of students who moved to E1 + 34 + 8 + Number of students who moved to E4 + 2 + 2 = 46

i.e. Number of students who moved from to E1 = Number of students who moved from to E4 = 0

		To Elective						
		E1	E2	E3	E4	E5	E6	Total
From Elective	E1	9	5	10	1	4	2	31
	E2	0	34	8	0	2	2	46
	E3	2	6	25			2	36
	E4		3	2	14		4	25
	E5		5			30		38
	E6		7	3		2	9	23
	E7	4	16	30	5	5	41	101

For elective E4,

Number of students who moved to E1 + 3 + 2 + 14 + Number of students who moved to E5 + 4 = 25

i.e. Number of students who moved from to E1 = Number of students who moved from to E5 = 1 {As the remaining blanks can be filled by either 0 or 1}

Downloaded from cracku.in

		To Elective						
		E1	E2	E3	E4	E5	E6	Total
From Elective	E1	9	5	10	1	4	2	31
	E2	0	34	8	0	2	2	46
	E3	2	6	25			2	36
	E4	1	3	2	14	1	4	25
	E5		5			30		38
	E6		7	3		2	9	23
	E7	4	16	30	5	5	41	101

For elective E6,

Number of students who moved to E1 + 7 + 3 + Number of students who moved to E4 + 2 + 9 = 23

i.e. Number of students who moved from to E1 = Number of students who moved from to E4 = 1 {As the remaining blanks can be filled by either 0 or 1}

		To Elective						
		E1	E2	E3	E4	E5	E6	Total
From Elective	E1	9	5	10	1	4	2	31
	E2	0	34	8	0	2	2	46
	E3	2	6	25			2	36
	E4	1	3	2	14	1	4	25
	E5		5			30		38
	E6	1	7	3	1	2	9	23
	E7	4	16	30	5	5	41	101

It is given that after the reshuffle, the number of students in E4 was 3 more than that in E1.
As of now the number of students enrolled in E4 after reshuffle = 1 + 0 + E3 to E4 + 14 + E5 to E4 + 1 + 5 = 21 + {E3 to E4} + {E5 to E4}

Also, the number of students enrolled in E1 after reshuffle = 9 + 0 + 2 + 1 + E5 to E1 + 1 + 4 = 17 + E5 to E1.

Hence, it is possible only when E5 to E1 = 1 and E3 to E4 = E5 to E4 = 0.

		To Elective						
		E1	E2	E3	E4	E5	E6	Total
From Elective	E1	9	5	10	1	4	2	31
	E2	0	34	8	0	2	2	46
	E3	2	6	25	0		2	36
	E4	1	3	2	14	1	4	25
	E5	1	5		0	30		38
	E6	1	7	3	1	2	9	23
	E7	4	16	30	5	5	41	101

Remaining blank places can be filled easily as we know the total sum of each row.

Therefore, the number of students who moved from E3 to E5 = the number of students who moved from E5 to E3 = the number of students who moved from E5 to E6 = 1.

Downloaded from cracku.in

		To Elective						
		E1	E2	E3	E4	E5	E6	Total
From Elective	E1	9	5	10	1	4	2	31
	E2	0	34	8	0	2	2	46
	E3	2	6	25	0	1	2	36
	E4	1	3	2	14	1	4	25
	E5	1	5	1	0	30	1	38
	E6	1	7	3	1	2	9	23
	E7	4	16	30	5	5	41	101
	Total	18	76	79	21	45	61	300

Form the table we can see that the number of students who enrolled for E1 and E4 decreased from 31 and 25 to 18 and 21 respectively.

Therefore, option C is the correct answer.

Question 40

After the change process, which of the following is the correct sequence of number of students in the six electives E 1 to E6?

A 19, 76, 79, 21, 45, 60

B 19, 76, 78, 22, 45, 60

C 18, 76, 79, 23, 43, 61

D 18, 76, 79, 21, 45, 61

Answer: D

Explanation:

From the table we can say that number of students who opted for E2 after reshuffle = 5 + 34 + 6 + 3 + 5 + 7 + 16 = 76.

It is given us that the number of students in E2 increased by 30 after the change process. Hence, we can say that the number of students who were enrolled in E2 before reshuffle = 76 - 30 = 46.

It is given that before the change process there were 10 more students in E2 than in E3. Therefore, the number of students who were enrolled in E3 before reshuffle = 46 - 10 = 36.

Number of students who moved from E1 to all other electives are known. Therefore, the number of students who were enrolled in E1 before reshuffle = 9 + 5 + 10 + 1 + 4 + 2 = 31.

It is given that before the change process there were 6 more students in E1 than in E4. Therefore, the number of students who were enrolled in E4 before reshuffle = 31 - 6 = 25.

Also, it is given that E4 had 2 more students than E6 before reshuffle. Therefore, the number of students who were enrolled in E6 before reshuffle = 25 - 2 = 23.

All the students from E7 moved to one of electives among E1 to E6. Therefore, the number of students who were enrolled in E7 before reshuffle = 4 + 16 + 30 + 5 + 5 + 41 = 101.

Except E5 we know the number of students who were enrolled in all electives. We also know that there were total 300 students who opted for exactly 1 elective.

Hence, the the number of students who were enrolled in E7 before reshuffle = 300 - (46+36+31+25+23+101) = 38.

For each elective, the number of students who were enrolled before reshuffle will be same as sum of the number of students who moved from that elective to another elective including no movement cases.

Downloaded from cracku.in

		To Elective						
		E1	E2	E3	E4	E5	E6	Total
From Elective	E1	9	5	10	1	4	2	31
	E2		34	8		2	2	46
	E3	2	6	25			2	36
	E4		3	2	14		4	25
	E5		5			30		38
	E6		7	3		2	9	23
	E7	4	16	30	5	5	41	101

For elective E2,

Number of students who moved to E1 + 34 + 8 + Number of students who moved to E4 + 2 + 2 = 46

i.e. Number of students who moved from to E1 = Number of students who moved from to E4 = 0

		To Elective						
		E1	E2	E3	E4	E5	E6	Total
From Elective	E1	9	5	10	1	4	2	31
	E2	0	34	8	0	2	2	46
	E3	2	6	25			2	36
	E4		3	2	14		4	25
	E5		5			30		38
	E6		7	3		2	9	23
	E7	4	16	30	5	5	41	101

For elective E4,

Number of students who moved to E1 + 3 + 2 + 14 + Number of students who moved to E5 + 4 = 25

i.e. Number of students who moved from to E1 = Number of students who moved from to E5 = 1 {As the remaining blanks can be filled by either 0 or 1}

		To Elective						
		E1	E2	E3	E4	E5	E6	Total
From Elective	E1	9	5	10	1	4	2	31
	E2	0	34	8	0	2	2	46
	E3	2	6	25			2	36
	E4	1	3	2	14	1	4	25
	E5		5			30		38
	E6		7	3		2	9	23
	E7	4	16	30	5	5	41	101

For elective E6,

Number of students who moved to E1 + 7 + 3 + Number of students who moved to E4 + 2 + 9 = 23

i.e. Number of students who moved from to E1 = Number of students who moved from to E4 = 1 {As the remaining blanks can be filled by either 0 or 1}

Downloaded from cracku.in

		To Elective						
		E1	E2	E3	E4	E5	E6	Total
From Elective	E1	9	5	10	1	4	2	31
	E2	0	34	8	0	2	2	46
	E3	2	6	25			2	36
	E4	1	3	2	14	1	4	25
	E5		5			30		38
	E6	1	7	3	1	2	9	23
	E7	4	16	30	5	5	41	101

It is given that after the reshuffle, the number of students in E4 was 3 more than that in E1. As of now the number of students enrolled in E4 after reshuffle = 1 + 0 + E3 to E4 + 14 + E5 to E4 + 1 + 5 = 21 + {E3 to E4} + {E5 to E4}

Also, the number of students enrolled in E1 after reshuffle = 9 + 0 + 2 + 1 + E5 to E1 + 1 + 4 = 17 + E5 to E1.

Hence, it is possible only when E5 to E1 = 1 and E3 to E4 = E5 to E4 = 0.

		To Elective						
		E1	E2	E3	E4	E5	E6	Total
From Elective	E1	9	5	10	1	4	2	31
	E2	0	34	8	0	2	2	46
	E3	2	6	25	0		2	36
	E4	1	3	2	14	1	4	25
	E5	1	5		0	30		38
	E6	1	7	3	1	2	9	23
	E7	4	16	30	5	5	41	101

Remaining blank places can be filled easily as we know the total sum of each row.

Therefore, the number of students who moved from E3 to E5 = the number of students who moved from E5 to E3 = the number of students who moved from E5 to E6 = 1.

		To Elective						
		E1	E2	E3	E4	E5	E6	Total
From Elective	E1	9	5	10	1	4	2	31
	E2	0	34	8	0	2	2	46
	E3	2	6	25	0	1	2	36
	E4	1	3	2	14	1	4	25
	E5	1	5	1	0	30	1	38
	E6	1	7	3	1	2	9	23
	E7	4	16	30	5	5	41	101
	Total	18	76	79	21	45	61	300

Form the table, we can see that after the reshuffle the number of students in electives E1 to E6 are 18, 76, 79, 21, 45 and 61 in that order.

Therefore, option D is the correct answer.

Question 41

After the change process, which course among E1 to E6 had the largest change in its enrollment as a percentage of its original enrollment?

A E1

B E2

C E3

Downloaded from cracku.in

D E6

Answer: D

Explanation:
From the table we can say that number of students who opted for E2 after reshuffle = 5 + 34 + 6 + 3 + 5 + 7 + 16 = 76.

It is given us that the number of students in E2 increased by 30 after the change process. Hence, we can say that the number of students who were enrolled in E2 before reshuffle = 76 - 30 = 46.

It is given that before the change process there were 10 more students in E2 than in E3. Therefore, the number of students who were enrolled in E3 before reshuffle = 46 - 10 = 36.

Number of students who moved from E1 to all other electives are known. Therefore, the number of students who were enrolled in E1 before reshuffle = 9 + 5 + 10 + 1 + 4 + 2 = 31.

It is given that before the change process there were 6 more students in E1 than in E4. Therefore, the number of students who were enrolled in E4 before reshuffle = 31 - 6 = 25.

Also, it is given that E4 had 2 more students than E6 before reshuffle. Therefore, the number of students who were enrolled in E6 before reshuffle = 25 - 2 = 23.

All the students from E7 moved to one of electives among E1 to E6. Therefore, the number of students who were enrolled in E7 before reshuffle = 4 + 16 + 30 + 5 + 5 + 41 = 101.

Except E5 we know the number of students who were enrolled in all electives. We also know that there were total 300 students who opted for exactly 1 elective.

Hence, the the number of students who were enrolled in E7 before reshuffle = 300 - (46+36+31+25+23+101) = 38.

For each elective, the number of students who were enrolled before reshuffle will be same as sum of the number of students who moved from that elective to another elective including no movement cases.

		To Elective						
		E1	E2	E3	E4	E5	E6	Total
From Elective	E1	9	5	10	1	4	2	31
	E2		34	8		2	2	46
	E3	2	6	25			2	36
	E4		3	2	14		4	25
	E5		5			30		38
	E6		7	3		2	9	23
	E7	4	16	30	5	5	41	101

For elective E2,

Number of students who moved to E1 + 34 + 8 + Number of students who moved to E4 + 2 + 2 = 46

i.e. Number of students who moved from to E1 = Number of students who moved from to E4 = 0

		To Elective						
		E1	E2	E3	E4	E5	E6	Total
From Elective	E1	9	5	10	1	4	2	31
	E2	0	34	8	0	2	2	46
	E3	2	6	25			2	36
	E4		3	2	14		4	25
	E5		5			30		38
	E6		7	3		2	9	23
	E7	4	16	30	5	5	41	101

For elective E4,

Number of students who moved to E1 + 3 + 2 + 14 + Number of students who moved to E5 + 4 = 25

i.e. Number of students who moved from to E1 = Number of students who moved from to E5 = 1 {As the remaining blanks can be filled by either 0 or 1}

Downloaded from cracku.in

		To Elective						
		E1	E2	E3	E4	E5	E6	Total
From Elective	E1	9	5	10	1	4	2	31
	E2	0	34	8	0	2	2	46
	E3	2	6	25			2	36
	E4	1	3	2	14	1	4	25
	E5		5			30		38
	E6		7	3		2	9	23
	E7	4	16	30	5	5	41	101

For elective E6,

Number of students who moved to E1 + 7 + 3 + Number of students who moved to E4 + 2 + 9 = 23

i.e. Number of students who moved from to E1 = Number of students who moved from to E4 = 1 {As the remaining blanks can be filled by either 0 or 1}

		To Elective						
		E1	E2	E3	E4	E5	E6	Total
From Elective	E1	9	5	10	1	4	2	31
	E2	0	34	8	0	2	2	46
	E3	2	6	25			2	36
	E4	1	3	2	14	1	4	25
	E5		5			30		38
	E6	1	7	3	1	2	9	23
	E7	4	16	30	5	5	41	101

It is given that after the reshuffle, the number of students in E4 was 3 more than that in E1. As of now the number of students enrolled in E4 after reshuffle = 1 + 0 + E3 to E4 + 14 + E5 to E4 + 1 + 5 = 21 + {E3 to E4} + {E5 to E4}

Also, the number of students enrolled in E1 after reshuffle = 9 + 0 + 2 + 1 + E5 to E1 + 1 + 4 = 17 + E5 to E1.

Hence, it is possible only when E5 to E1 = 1 and E3 to E4 = E5 to E4 = 0.

		To Elective						
		E1	E2	E3	E4	E5	E6	Total
From Elective	E1	9	5	10	1	4	2	31
	E2	0	34	8	0	2	2	46
	E3	2	6	25	0		2	36
	E4	1	3	2	14	1	4	25
	E5	1	5		0	30		38
	E6	1	7	3	1	2	9	23
	E7	4	16	30	5	5	41	101

Remaining blank places can be filled easily as we know the total sum of each row.

Therefore, the number of students who moved from E3 to E5 = the number of students who moved from E5 to E3 = the number of students who moved from E5 to E6 = 1.

Downloaded from cracku.in

		To Elective						
		E1	E2	E3	E4	E5	E6	Total
From Elective	E1	9	5	10	1	4	2	31
	E2	0	34	8	0	2	2	46
	E3	2	6	25	0	1	2	36
	E4	1	3	2	14	1	4	25
	E5	1	5	1	0	30	1	38
	E6	1	7	3	1	2	9	23
	E7	4	16	30	5	5	41	101
	Total	18	76	79	21	45	61	300

We are asked the largest change in its enrollment as a percentage of its original enrollment for all 6 electives but as we can see there are only 4 electives. Hence, we will check only for E1, E2, E3 and E6.

The percentage change in the number of students for E1 = $\frac{18-31}{31} \times 100 \approx 42\ \%$

The percentage change in the number of students for E2 = $\frac{76-46}{46} \times 100 \approx 65\ \%$

The percentage change in the number of students for E3 = $\frac{79-36}{36} \times 100 \approx 119\ \%$

The percentage change in the number of students for E6 = $\frac{61-23}{23} \times 100 \approx 165\ \%$

We can see that the percent change in the number of student for E6 is the largest. Therefore, option D is the correct answer.

CAT Percentile Predictor

Question 42

Later, the college imposed a condition that if after the change of electives, the enrollment in any elective (other than E7) dropped to less than 20 students, all the students who had left that course will be required to re-enroll for that elective.
Which of the following is a correct sequence of electives in decreasing order of their final enrollments?

A E2, E3, E6, E5, E1, E4

B E3, E2, E6, E5, E4, E1

C E2, E5, E3, E1, E4, E6

D E2, E3, E5, E6, E1, E3

Answer: A

Explanation:
From the table we can say that number of students who opted for E2 after reshuffle = 5 + 34 + 6 + 3 + 5 + 7 + 16 = 76.

It is given us that the number of students in E2 increased by 30 after the change process. Hence, we can say that the number of students who were enrolled in E2 before reshuffle = 76 - 30 = 46.

It is given that before the change process there were 10 more students in E2 than in E3. Therefore, the number of students who were enrolled in E3 before reshuffle = 46 - 10 = 36.

Number of students who moved from E1 to all other electives are known. Therefore, the number of students who were enrolled in E1 before reshuffle = 9 + 5 + 10 + 1 + 4 + 2 = 31.

It is given that before the change process there were 6 more students in E1 than in E4. Therefore, the number of students who were enrolled in E4 before reshuffle = 31 - 6 = 25.

Also, it is given that E4 had 2 more students than E6 before reshuffle. Therefore, the number of students who were enrolled in E6 before reshuffle = 25 - 2 = 23.

Downloaded from cracku.in

All the students from E7 moved to one of electives among E1 to E6. Therefore, the number of students who were enrolled in E7 before reshuffle = 4 + 16 + 30 + 5 + 5 + 41 = 101.

Except E5 we know the number of students who were enrolled in all electives. We also know that there were total 300 students who opted for exactly 1 elective.

Hence, the the number of students who were enrolled in E7 before reshuffle = 300 - (46+36+31+25+23+101) = 38.

For each elective, the number of students who were enrolled before reshuffle will be same as sum of the number of students who moved from that elective to another elective including no movement cases.

		To Elective						
		E1	E2	E3	E4	E5	E6	Total
From Elective	E1	9	5	10	1	4	2	31
	E2		34	8		2	2	46
	E3	2	6	25			2	36
	E4		3	2	14		4	25
	E5		5			30		38
	E6		7	3		2	9	23
	E7	4	16	30	5	5	41	101

For elective E2,

Number of students who moved to E1 + 34 + 8 + Number of students who moved to E4 + 2 + 2 = 46

i.e. Number of students who moved from to E1 = Number of students who moved from to E4 = 0

		To Elective						
		E1	E2	E3	E4	E5	E6	Total
From Elective	E1	9	5	10	1	4	2	31
	E2	0	34	8	0	2	2	46
	E3	2	6	25			2	36
	E4		3	2	14		4	25
	E5		5			30		38
	E6		7	3		2	9	23
	E7	4	16	30	5	5	41	101

For elective E4,

Number of students who moved to E1 + 3 + 2 + 14 + Number of students who moved to E5 + 4 = 25

i.e. Number of students who moved from to E1 = Number of students who moved from to E5 = 1 {As the remaining blanks can be filled by either 0 or 1}

		To Elective						
		E1	E2	E3	E4	E5	E6	Total
From Elective	E1	9	5	10	1	4	2	31
	E2	0	34	8	0	2	2	46
	E3	2	6	25			2	36
	E4	1	3	2	14	1	4	25
	E5		5			30		38
	E6		7	3		2	9	23
	E7	4	16	30	5	5	41	101

For elective E6,

Number of students who moved to E1 + 7 + 3 + Number of students who moved to E4 + 2 + 9 = 23

i.e. Number of students who moved from to E1 = Number of students who moved from to E4 = 1 {As the remaining blanks can be filled by either 0 or 1}

Downloaded from cracku.in

		To Elective						
		E1	E2	E3	E4	E5	E6	Total
From Elective	E1	9	5	10	1	4	2	31
	E2	0	34	8	0	2	2	46
	E3	2	6	25			2	36
	E4	1	3	2	14	1	4	25
	E5		5			30		38
	E6	1	7	3	1	2	9	23
	E7	4	16	30	5	5	41	101

It is given that after the reshuffle, the number of students in E4 was 3 more than that in E1. As of now the number of students enrolled in E4 after reshuffle = 1 + 0 + E3 to E4 + 14 + E5 to E4 + 1 + 5 = 21 + {E3 to E4} + {E5 to E4}

Also, the number of students enrolled in E1 after reshuffle = 9 + 0 + 2 + 1 + E5 to E1 + 1 + 4 = 17 + E5 to E1.

Hence, it is possible only when E5 to E1 = 1 and E3 to E4 = E5 to E4 = 0.

		To Elective						
		E1	E2	E3	E4	E5	E6	Total
From Elective	E1	9	5	10	1	4	2	31
	E2	0	34	8	0	2	2	46
	E3	2	6	25	0		2	36
	E4	1	3	2	14	1	4	25
	E5	1	5		0	30		38
	E6	1	7	3	1	2	9	23
	E7	4	16	30	5	5	41	101

Remaining blank places can be filled easily as we know the total sum of each row.

Therefore, the number of students who moved from E3 to E5 = the number of students who moved from E5 to E3 = the number of students who moved from E5 to E6 = 1.

		To Elective						
		E1	E2	E3	E4	E5	E6	Total
From Elective	E1	9	5	10	1	4	2	31
	E2	0	34	8	0	2	2	46
	E3	2	6	25	0	1	2	36
	E4	1	3	2	14	1	4	25
	E5	1	5	1	0	30	1	38
	E6	1	7	3	1	2	9	23
	E7	4	16	30	5	5	41	101
	Total	18	76	79	21	45	61	300

We can see from the table that number of students enrolled in E1 dropped to 18. Hence, all the students who moved from E1 to any other elective will have to re-enroll in E1.

We can see that the number of students who enrolled for E1 prior to reshuffle = 31. Out of these 31 students, 9 students didn't move to any other elective whereas remaining 22 students moved to other electives. Hence, all these 22 students have to re-enroll in E1.

Therefore, the total number of students in E1 post re-enrollment = 18 + 22 = 40 which is shown in the table.

Downloaded from cracku.in

		To Elective						
		E1	E2	E3	E4	E5	E6	Total
From Elective	E1	31	0	0	0	0	0	31
	E2	0	34	8	0	2	2	46
	E3	2	6	25	0	1	2	36
	E4	1	3	2	14	1	4	25
	E5	1	5	1	0	30	1	38
	E6	1	7	3	1	2	9	23
	E7	4	16	30	5	5	41	101
	Total	40	71	69	20	41	59	300

Therefore, the sequence of electives in decreasing order of their final enrollments = E2, E3, E6, E5, E1, E4.

Hence, option A is the correct answer.

Instructions

An old woman had the following assets:
(a) Rs. 70 lakh in bank deposits
(b) 1 house worth Rs. 50 lakh
(c) 3 flats, each worth Rs. 30 lakh
(d) Certain number of gold coins, each worth Rs. 1 lakh
She wanted to distribute her assets among her three children; Neeta, Seeta and Geeta.
The house, any of the flats or any of the coins were not to be split. That is, the house went entirely to one child; a flat went to one child and similarly, a gold coin went to one child.

Question 43

Among the three, Neeta received the least amount in bank deposits, while Geeta received the highest. The value of the assets was distributed equally among the children, as were the gold coins.
How much did Seeta receive in bank deposits (in lakhs of rupees)?

A 30

B 40

C 20

D 10

Answer: C

Explanation:
Neeta received least amount in bank deposits implies she received highest amount in property and the vice-versa for Geeta. The assets are 3 flats worth 90 lakh,a house worth 50 lakh, and a deposit worth 70 lakh. The total value of assets is 210 lakhs. They are divided equally, so each will receive assets worth 70 lakh.

No one daughter can get 3 flats as the total value of asset will be 90 lakhs which is greater than actual share.

All three daughters can't get 1-1 flat each as well. In that case, the daughter who owns 1 flat and the house will have assets worth 30+50 = 80 lakhs which is more than the actual share. Hence, we can conclude the one of the three daughter gets 2 flats and 10 lakhs bank deposit.

Out of the remaining two daughters, one will get the house and bank deposit worth 20 lakhs and the other one must have 1 flat and 40 lakhs in bank deposit. On the basis of bank distribution we can easily determine that property and bank deposits for each Neera, Seeta and Geeta.

	Neeta	Seeta	Geeta
Property	2 flats worth 60 lakhs	house worth 50 lakhs	1 flat worth 30 lakhs
Bank deposits	10 lakhs	20 lakhs	40 lakhs

From the table, we can see that Seeta must have received Rs. 20 lakh in bank deposits. Hence, option C is the correct answer.

Downloaded from cracku.in

Question 44

Among the three, Neeta received the least amount in bank deposits, while Geeta received the highest. The value of the assets was distributed equally among the children, as were the gold coins.

How many flats did Neeta receive?

Answer:2

Explanation:
Neeta received least amount in bank deposits implies she received highest amount in property and the vice-versa for Geeta. The assets are 3 flats worth 90 lakh,a house worth 50 lakh, and a deposit worth 70 lakh. The total value of assets is 210 lakhs. They are divided equally, so each will receive assets worth 70 lakh.

No one daughter can get 3 flats as the total value of asset will be 90 lakhs which is greater than actual share.

All three daughters can't get 1-1 flat each as well. In that case, the daughter who owns 1 flat and the house will have assets worth 30+50 = 80 lakhs which is more than the actual share. Hence, we can conclude the one of the three daughter gets 2 flats and 10 lakhs bank deposit.

Out of the remaining two daughters, one will get the house and bank deposit worth 20 lakhs and the other one must have 1 flat and 40 lakhs in bank deposit. On the basis of bank distribution we can easily determine that property and bank deposits for each Neera, Seeta and Geeta.

	Neeta	Seeta	Geeta
Property	2 flats worth 60 lakhs	house worth 50 lakhs	1 flat worth 30 lakhs
Bank deposits	10 lakhs	20 lakhs	40 lakhs

From the table, we can see that Neeta received 2 flats.

About CAT exam

Question 45

The value of the assets distributed among Neeta, Seeta and Geeta was in the ratio of 1:2:3, while the gold coins were distributed among them in the ratio of 2:3:4. One child got all three flats and she did not get the house. One child, other than Geeta, got Rs. 30 lakh in bank deposits.
How many gold coins did the old woman have?

A 72

B 90

C 180

D 216

Answer: B

Explanation:
Let the total number of gold coins with the old woman be '9n'.
Total value of the assets with the old woman = 50 + 3*30 + 70 + 9n = 210+9n.
We know that the assets have been distributed in the ratio 1:2:3.
Therefore, Neeta must have received 35+1.5n (by value), Seeta must have received 70+3n and Geeta must have received 105+4.5n.
Further, it has been given that the gold coins distributed were in the ratio 2:3:4.
Therefore, the number of gold coins with Neeta must be '2n', Seeta must be '3n' and Geeta must be '4n'.
Seeta has '3n' gold coins. Therefore, the total value of the assets with her must be 70. Seeta could not have inherited all the flats.
Therefore, Seeta must have received the house (worth 50 lakh) and 20 lakh from bank deposits.

We know that Geeta did not receive Rs. 30 lakh from the bank deposits. Therefore, Neeta must have received Rs. 30 lakh.
The remaining 5 lakh must be contributed by the gold coins (Since there is no other asset worth 5 lakh).
=> 5 + 1.5n = 2n
=> 0.5n = 5
=> n = 10

Downloaded from cracku.in

The old-woman must have had 10*9 = 90 gold coins. Therefore, option B is the right answer.

Question 46

The value of the assets distributed among Neeta, Seeta and Geeta was in the ratio of 1:2:3, while the gold coins were distributed among them in the ratio of 2:3:4. One child got all three flats and she did not get the house. One child, other than Geeta, got Rs. 30 lakh in. bank deposits.
How much did Geeta get in bank deposits (in lakhs of rupees)?

Answer:20

Explanation:
Let the total number of gold coins with the old woman be '9n'.
Total value of the assets with the old woman = 50 + 3*30 + 70 + 9n = 210+9n.
We know that the assets have been distributed in the ratio 1:2:3.
Therefore, Neeta must have received 35+1.5n (by value), Seeta must have received 70+3n and Geeta must have received 105+4.5n.
Further, it has been given that the gold coins distributed were in the ratio 2:3:4.
Therefore, the number of gold coins with Neeta must be '2n', Seeta must be '3n' and Geeta must be '4n'.
Seeta has 3n gold coins. Therefore, the total value of the assets with her must be 70. Seeta could not have inherited all the flats.
Therefore, Seeta must have received the house (worth 50 lakh) and 20 lakh from bank deposits.

We know that Geeta did not receive Rs. 30 lakh from the bank deposits. Therefore, Neeta must have received Rs. 30 lakh.
The remaining 5 lakh must be contributed by the gold coins (Since there is no other asset worth 5 lakh).
=> 5 + 1.5n = 2n
=> 0.5n = 5
=> n = 10
The oldwoman must have had 10*9 = 90 gold coins.
Total assets = 210 + 90*1 = 300 lakh
Neeta has received 50 lakh in total, Seeta has received 100 lakh and Geeta has received 150 lakh.
Geeta must have received 90 lakh from 3 flats. Out of the remaining 60 lakh, 4*10 = 40 lakh has been contributed by the gold coins. Geeta must have received 150 - 90 - 40 = 20 lakh from bank deposits. Therefore, 20 is the right answer.

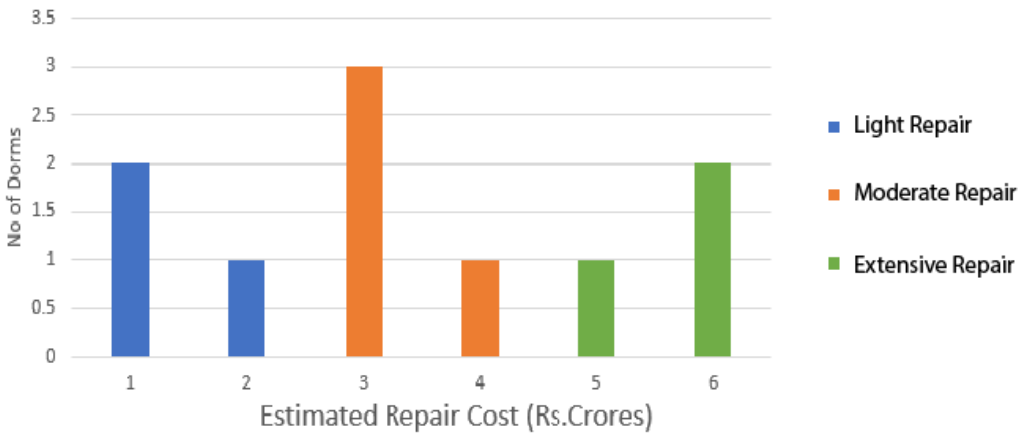

Instructions

At a management school, the oldest M dorms, numbered 1 to 10, need to be repaired urgently. This following diagram represents the estimated repair costs (in Rs. Crores for, the 10 dorms. For any dorm, the estimated repair cost (in Rs. Crores) is an integer. Repairs with estimated cost Rs. 1 or 2 Crores are considered light repairs, repairs with estimated cost Rs. 3 or 4 are considered moderate repairs and repairs with estimated cost Rs. 5 or 6 Crores are considered extensive repairs.

Further, the following information is known.
1. Odd-numbered dorms do not need light repair; even-numbered dorms do not need moderate repair and dorms, whose numbers are divisible by 3, do not need extensive repair.
2. Dorms 4 to 9 all need different repair costs, with Dorm 7 needing the maximum and Dorm 8 needing the minimum.

Question 47

Which of the following is NOT necessarily true?

A Dorm 1 needs a moderate repair

Downloaded from cracku.in

B Dorm 5 repair will cost no more than Rs. 4 Crores

C Dorm 7 needs an extensive repair

D Dorm 10 repair will cost no more than Rs. 4 Crores

Answer: D

Explanation:
Odd numbered dorms need either moderate or extensive repair.

Even numbered dorms need either light or extensive repair.

Type of repair	Light	Moderate	Extensive
(Possible dorms)	2, 4, 6, 8, 10	1, 3, 5, 7, 9	1, 2, 4, 5, 7, 8, 10
Distribution	2 (1 crore) 1 (2 crore)	3 (3 crore) 1 (4 crore)	1 (5 crore) 2 (6 crore)
Dorm numbers (Definite)			

It has been given that dorms 4 to 9 all require different repairing costs. The dorms 3 and 9 should require moderate repair (going by the table). Dorm 7 costs the highest. Therefore, dorm 7 should require 6 crores to repair. Dorm 8 requires the least cost to repair. Therefore, dorm 8 should cost 1 crore to repair. We can eliminate these dorm numbers from other 2 lists.

Type of repair	Light	Moderate	Extensive
(Possible dorms)	2, 4, 6, 10		2, 4, 10
Distribution	2 (1 crore) 1 (2 crore)	3 (3 crore) 1 (4 crore)	1 (5 crore) 2 (6 crore)
Dorm numbers (Definite)	8	1, 3, 5, 9	7

Dorms 4 to 9 cost different costs to repair. => Both dorms 5 and 9 cannot require the same cost of repair. Dorms 1 and 3 should require 3 crores to repair.

Dorm 6 should require light repair (2 crores) since dorm 8 requires 1 crore to repair.
=> Dorm 4 requires 5 crore to repair.

Dorm	1	2	3	4	5	6	7	8	9	10
Cost	3	1 or 6	3	5	3 or 4	2	6	1	3 or 4	1 or 6

We can see that all options except option D are definitely true. Option D cannot be ascertained to be true. Dorm 10 can cost Rs. 1 crore or Rs. 6 crores to repair. Therefore, option D is the right answer.

Know the CAT Percentile Required for IIM Calls

Question 48

What is the total cost of repairing the odd-numbered dorms (in Rs. Crores)?

Answer:19

Explanation:

Downloaded from cracku.in

Odd numbered dorms need either moderate or extensive repair.

Even numbered dorms need either light or extensive repair.

Type of repair	Light	Moderate	Extensive
(Possible dorms)	2, 4, 6, 8, 10	1, 3, 5, 7, 9	1, 2, 4, 5, 7, 8, 10
Distribution	2 (1 crore) 1 (2 crore)	3 (3 crore) 1 (4 crore)	1 (5 crore) 2 (6 crore)
Dorm numbers (Definite)			

It has been given that dorms 4 to 9 all require different repairing costs. The dorms 3 and 9 should require moderate repair (going by the table). Dorm 7 costs the highest. Therefore, dorm 7 should require 6 crores to repair. Dorm 8 requires the least cost to repair. Therefore, dorm 8 should cost 1 crore to repair. We can eliminate these dorm numbers from other 2 lists.

Type of repair	Light	Moderate	Extensive
(Possible dorms)	2, 4, 6, 10		2, 4, 10
Distribution	2 (1 crore) 1 (2 crore)	3 (3 crore) 1 (4 crore)	1 (5 crore) 2 (6 crore)
Dorm numbers (Definite)	8	1, 3, 5, 9	7

Dorms 4 to 9 cost different costs to repair. => Both dorms 5 and 9 cannot require the same cost of repair. Dorms 1 and 3 should require 3 crores to repair.

Dorm 6 should require light repair (2 crores) since dorm 8 requires 1 crore to repair.
=> Dorm 4 requires 5 crore to repair.

Dorm	1	2	3	4	5	6	7	8	9	10
Cost	3	1 or 6	3	5	3 or 4	2	6	1	3 or 4	1 or 6

Cost = 3 + 3 + 6 + 3 + 4 = Rs.19 crores. Therefore, 19 is the correct answer.

Question 49

Suppose further that:
1. 4 of the 10 dorms needing repair are women's dorms and need a total of Rs. 20 Crores for repair.
2. Only one of Dorms 1 to 5 is a women's dorm.
What is the cost for repairing Dorm 9 (in Rs. Crores)?

Answer:3

Explanation:
Odd numbered dorms need either moderate or extensive repair.

Even numbered dorms need either light or extensive repair.

Downloaded from cracku.in

Type of repair	Light	Moderate	Extensive
(Possible dorms)	2, 4, 6, 8, 10	1, 3, 5, 7, 9	1, 2, 4, 5, 7, 8, 10
Distribution	2 (1 crore) 1 (2 crore)	3 (3 crore) 1 (4 crore)	1 (5 crore) 2 (6 crore)
Dorm numbers (Definite)			

It has been given that dorms 4 to 9 all require different repairing costs. The dorms 3 and 9 should require moderate repair (going by the table). Dorm 7 costs the highest. Therefore, dorm 7 should require 6 crores to repair. Dorm 8 requires the least cost to repair. Therefore, dorm 8 should cost 1 crore to repair. We can eliminate these dorm numbers from other 2 lists.

Type of repair	Light	Moderate	Extensive
(Possible dorms)	2, 4, 6, 10		2, 4, 10
Distribution	2 (1 crore) 1 (2 crore)	3 (3 crore) 1 (4 crore)	1 (5 crore) 2 (6 crore)
Dorm numbers (Definite)	8	1, 3, 5, 9	7

Dorms 4 to 9 cost different costs to repair. => Both dorms 5 and 9 cannot require the same cost of repair. Dorms 1 and 3 should require 3 crores to repair.

Dorm 6 should require light repair (2 crores) since dorm 8 requires 1 crore to repair.
=> Dorm 4 requires 5 crore to repair.

Dorm	1	2	3	4	5	6	7	8	9	10
Cost	3	1 or 6	3	5	3 or 4	2	6	1	3 or 4	1 or 6

There are 3 dorms from 6 to 10 which are women's dorms.

It has been given that the cost of repairing the woman dorms add up to 20. Therefore, the distribution of the costs should be 6+6+5+3. Dorm 4 is the dorm whose number is below 5 but is a woman's dorm. Therefore, dorm 9 should cost Rs.3 crores to repair. Dorm 8 cannot be a woman's dorm. Therefore, dorm 10 should be a woman's dorm and should cost Rs. 6 crore to repair.

Dorm 9 will cost Rs.9 crore to repair and hence, 9 is the correct answer.

Question 50

Suppose further that:
1. 4 of the 10 dorms needing repair are women's dorms and need a total of Rs. 20 Crores for repair.
2. Only one of Dorms 1 to 5 is a women's dorm.
Which of the following is a women's dorm?

A Dorm 2

B Dorm 5

C Dorm 8

D Dorm 10

Answer: D

Explanation:

Downloaded from cracku.in

Odd numbered dorms need either moderate or extensive repair.

Even numbered dorms need either light or extensive repair.

Type of repair	Light	Moderate	Extensive
(Possible dorms)	2, 4, 6, 8, 10	1, 3, 5, 7, 9	1, 2, 4, 5, 7, 8, 10
Distribution	2 (1 crore) 1 (2 crore)	3 (3 crore) 1 (4 crore)	1 (5 crore) 2 (6 crore)
Dorm numbers (Definite)			

It has been given that dorms 4 to 9 all require different repairing costs. The dorms 3 and 9 should require moderate repair (going by the table). Dorm 7 costs the highest. Therefore, dorm 7 should require 6 crores to repair. Dorm 8 requires the least cost to repair. Therefore, dorm 8 should cost 1 crore to repair. We can eliminate these dorm numbers from other 2 lists.

Type of repair	Light	Moderate	Extensive
(Possible dorms)	2, 4, 6, 10		2, 4, 10
Distribution	2 (1 crore) 1 (2 crore)	3 (3 crore) 1 (4 crore)	1 (5 crore) 2 (6 crore)
Dorm numbers (Definite)	8	1, 3, 5, 9	7

Dorms 4 to 9 cost different costs to repair. => Both dorms 5 and 9 cannot require the same cost of repair. Dorms 1 and 3 should require 3 crores to repair.

Dorm 6 should require light repair (2 crores) since dorm 8 requires 1 crore to repair.
=> Dorm 4 requires 5 crore to repair.

Dorm	1	2	3	4	5	6	7	8	9	10
Cost	3	1 or 6	3	5	3 or 4	2	6	1	3 or 4	1 or 6

It has been given that the cost of repairing the woman dorms add up to 20. Therefore, the distribution of the costs should be 6+6+5+3. Dorm 4 is the dorm whose number is below 5 but is a woman's dorm. Therefore, dorm 9 should cost Rs.3 crores to repair. Dorm 8 cannot be a woman's dorm. Therefore, dorm 10 should be a woman's dorm and should cost Rs. 6 crore to repair.

Hence, Option D is the right answer.

How to prepare for Logical Reasoning for CAT

Instructions

A tea taster was assigned to rate teas from six different locations — Munnar, Wayanad, Ooty, Darjeeling, Assam and Himachal: These teas were placed in six cups, numbered 1 to 6, not necessarily in the same order. The tea taster was asked to rate these teas on the strength of their flavour on a scale of 1 to 10. He gave a unique integer rating to each tea. Some other information is given below:
a: Cup 6 contained tea from Himachal.
2. Tea from Ooty got the highest rating, but it was not in Cup 3.
3. The rating of tea in Cup 3 was double the rating of the tea in Cup 5.
4. Only two cups got ratings in even numbers.
5. Cup 2 got the minimum rating and this rating was an even number.
6. Tea in Cup 3 got a higher rating than that in Cup 1.
7. The rating of tea from Wayanad was more than the rating of tea from Munnar, but less than that from Assam.

Downloaded from cracku.in

Question 51

What was the second highest rating given?

Answer:7

Explanation:
Now we are given that the lowest rating is an even number and only 2 cups got an even number rating.
Let's take cases:-
1. The lowest rating is 4
If the lowest rating in 4 then the other ratings will be in the range 5-10.
From this we need 4 odd and 1 even numbers.
This is not possible as there are only 3 odd numbers from 5-10.
Thus, the lowest rating is not 4.
2. The lowest rating is 2.
If the lowest rating in 4 then the other ratings will be in the range 5-10.
From this we need 4 odd and 1 even numbers.
This is possible when the odd ratings are 3,5,7 and 9.
We are given that the highest rating is not even. Thus, 10 rating is not possible.
We are also given that the rating of tea in Cup 3 was double the rating of the tea in Cup 5.
Thus, the rating of the tea in cup 3 is an even number.
Thus, the rating of the tea in cup 5 must be an odd number.
Only 1 such pair is possible of 3 and 6.
Thus, the tea in cup 2 got the rating of 2.
The tea in cup 3 got a rating of 6 and the tea in cup 5 got a rating of 3.
We are given that:-
Tea in Cup 3 got a higher rating than that in Cup 1.
Thus, the tea in cup 1 got a rating of 5.
Cup 6 contained tea from Himachal and the Tea from Ooty got the highest rating.
Thus, cup 6 got a rating of 7 and cup 4 got a rating of 9.
The table is as shown below:-

Cup no.	1	2	3	4	5	6
Rating	5	2	6	9	3	7
Place				Ooty		Himachal

Hence, 7 is the 2nd highest rating given.

Question 52

What was the number of the cup that contained tea from Ooty?

Answer:4

Explanation:
Now we are given that the lowest rating is an even number and only 2 cups got an even number rating.
Let's take cases:-
1. The lowest rating is 4
If the lowest rating in 4 then the other ratings will be in the range 5-10.
From this we need 4 odd and 1 even numbers.
This is not possible as there are only 3 odd numbers from 5-10.
Thus, the lowest rating is not 4.
2. The lowest rating is 2.
If the lowest rating in 4 then the other ratings will be in the range 5-10.
From this we need 4 odd and 1 even numbers.
This is possible when the odd ratings are 3,5,7 and 9.
We are given that the highest rating is not even. Thus, 10 rating is not possible.
We are also given that the rating of tea in Cup 3 was double the rating of the tea in Cup 5.
Thus, the rating of the tea in cup 3 is an even number.
Thus, the rating of the tea in cup 5 must be an odd number.
Only 1 such pair is possible of 3 and 6.
Thus, the tea in cup 2 got the rating of 2.
The tea in cup 3 got a rating of 6 and the tea in cup 5 got a rating of 3.
We are given that:-

Downloaded from cracku.in

Tea in Cup 3 got a higher rating than that in Cup 1.
Thus, the tea in cup 1 got a rating of 5.
Cup 6 contained tea from Himachal and the Tea from Ooty got the highest rating.
Thus, cup 6 got a rating of 7 and cup 4 got a rating of 9.
The table is as shown below:-

Cup no.	1	2	3	4	5	6
Rating	5	2	6	9	3	7
Place				Ooty		Himachal

Thus, 4 was the number of the cup that contained tea from Ooty.

Question 53

If the tea from Munnar did not get the minimum rating, what was the rating of the tea from Wayanad?

A 3

B 5

C 1

D 6

Answer: B

Explanation:
Now we are given that the lowest rating is an even number and only 2 cups got an even number rating.
Let's take cases:-
1. The lowest rating is 4
If the lowest rating in 4 then the other ratings will be in the range 5-10.
From this we need 4 odd and 1 even numbers.
This is not possible as there are only 3 odd numbers from 5-10.
Thus, the lowest rating is not 4.
2. The lowest rating is 2.
If the lowest rating in 4 then the other ratings will be in the range 5-10.
From this we need 4 odd and 1 even numbers.
This is possible when the odd ratings are 3,5,7 and 9.
We are given that the highest rating is not even. Thus, 10 rating is not possible.
We are also given that the rating of tea in Cup 3 was double the rating of the tea in Cup 5.
Thus, the rating of the tea in cup 3 is an even number.
Thus, the rating of the tea in cup 5 must be an odd number.
Only 1 such pair is possible of 3 and 6.
Thus, the tea in cup 2 got the rating of 2.
The tea in cup 3 got a rating of 6 and the tea in cup 5 got a rating of 3.
We are given that:-
Tea in Cup 3 got a higher rating than that in Cup 1.
Thus, the tea in cup 1 got a rating of 5.
Cup 6 contained tea from Himachal and the Tea from Ooty got the highest rating.
Thus, cup 6 got a rating of 7 and cup 4 got a rating of 9.
The table is as shown below:-

Cup no.	1	2	3	4	5	6
Rating	5	2	6	9	3	7
Place				Ooty		Himachal

If the tea from Munnar did not get the minimum rating then it must have got the 2 nd lowest rating as we know, Assam>Wyanand>Munnar.
Thus, Wyanand must have got a rating of 5.

Data Interpretation for CAT Questions (download pdf)

Question 54

If cups containing teas from Wayanad and Ooty had consecutive numbers, which of the following statements may be true?

Downloaded from cracku.in

A Cup 5 contains tea from Assam

B Cup 1 contains tea from Darjeeling

C Tea from Wayanad has got a rating of 6

D Tea from Darjeeling got the minimum rating

Answer: B

Explanation:
Now we are given that the lowest rating is an even number and only 2 cups got an even number rating.
Let's take cases:-
1. The lowest rating is 4
If the lowest rating in 4 then the other ratings will be in the range 5-10.
From this we need 4 odd and 1 even numbers.
This is not possible as there are only 3 odd numbers from 5-10.
Thus, the lowest rating is not 4.
2. The lowest rating is 2.
If the lowest rating in 4 then the other ratings will be in the range 5-10.
From this we need 4 odd and 1 even numbers.
This is possible when the odd ratings are 3,5,7 and 9.
We are given that the highest rating is not even. Thus, 10 rating is not possible.
We are also given that the rating of tea in Cup 3 was double the rating of the tea in Cup 5.
Thus, the rating of the tea in cup 3 is an even number.
Thus, the rating of the tea in cup 5 must be an odd number.
Only 1 such pair is possible of 3 and 6.
Thus, the tea in cup 2 got the rating of 2.
The tea in cup 3 got a rating of 6 and the tea in cup 5 got a rating of 3.
We are given that:-
Tea in Cup 3 got a higher rating than that in Cup 1.
Thus, the tea in cup 1 got a rating of 5.
Cup 6 contained tea from Himachal and the Tea from Ooty got the highest rating.
Thus, cup 6 got a rating of 7 and cup 4 got a rating of 9.
The table is as shown below:-

Cup no.	1	2	3	4	5	6
Rating	5	2	6	9	3	7
Place				Ooty		Himachal

It is given that the rating of Assam>Wayanad>Munnar

Hence, since Wayanad and Ooty are in consecutive cups, Wayanad can be either in cup number 3 or 5.

So Wayanad can only be in cup number 5, then Munnar will be in cup number 2. So Darjeeling and Assam can be in cup 1 and 3 in any order.

Hence B is a possibility.

Instructions

In an 8 X 8 chess board a queen placed any where can attack another piece if the piece is present in the same row, or in the same column or in any diagonal position in any possible 4 directions, provided there is no other piece in between in the path from the queen to that piece.

The columns are labelled a to h (left to right) and the rows are numbered 1 to 8 (bottom to top). The position of a piece is given by the combination of column and row labels. For example, position c5 means that the piece is in c^{th} column and 5th row.

Question 55

If the queen is at c5, and the other pieces at positions c2, g1, g3, g5 and a3, how many are under attack by the queen? There are no other pieces on the board.

A 2

Downloaded from cracku.in

B 3

C 4

D 5

Answer: C

Explanation:
Let us draw the diagram and mark position of various pieces as given in the question.

	a	b	c	d	e	f	g	h
8								
7								
6								
5			Queen				g5	
4								
3	a3						g3	
2			c2					
1							g1	

Attack line is shown by the yellow color. All the pieces on this line will be under attack.

	a	b	c	d	e	f	g	h
8								
7								
6								
5			Queen				g5	
4								
3	a3						g3	
2			c2					
1							g1	

From the diagram we can see that a3, g1, c2 and g5 are under attack. Hence, option C is the correct answer.

Question 56

If the other pieces are only at positions a1, a3, b4, d7, h7 and h8, then which of the following positions of the queen results in the maximum number of pieces being under attack?

A f8

B a7

C c1

D d3

Answer: D

Explanation:
Option (a): When queen is at f8. In this case h8 and b4 will be under attack.

Downloaded from cracku.in

	a	b	c	d	e	f	g	h
8						(f8)		h8
7				d7				h7
6								
5								
4		b4						
3	a3							
2								
1	a1							

Option (b): When queen is at a7. In this case a3 and d7 will be under attack.

	a	b	c	d	e	f	g	h
8								h8
7	(a7)			d7				h7
6								
5								
4		b4						
3	a3							
2								
1	a1							

Option (c): When queen is at c1. In this case a1 and a3 will be under attack.

	a	b	c	d	e	f	g	h
8								h8
7				d7				h7
6								
5								
4		b4						
3	a3							
2								
1	a1		(c1)					

Option (d): When queen is at d3. In this case a3, d7 and h3 will be under attack.

	a	b	c	d	e	f	g	h
8								h8
7				d7				h7
6								
5								
4		b4						
3	a3			(d3)				
2								
1	a1							

Therefore, we can say that option D is the correct answer.

Logical Reasoning for CAT Questions (download pdf)

Downloaded from cracku.in

Question 57

If the other pieces are only at positions a1, a3, b4, d7, h7 and h8, then from how many positions the queen cannot attack any of the pieces?

A 0

B 3

C 4

D 6

Answer: C

Explanation:

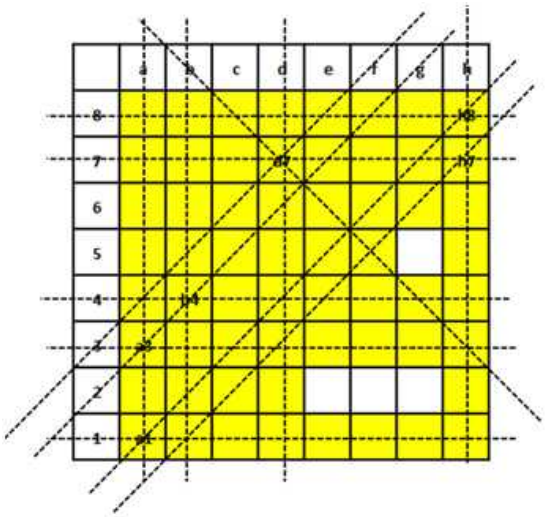

From the diagram we can see that except positions e2, f2, g2 and g5 queen can attack at least one among the given pieces.

Hence, we can say that there are exactly for position from where queen can't attack any of the given pieces. Therefore, option C is the correct answer.

Question 58

Suppose the queen is the only piece on the board and it is at position d5. In how many positions can another piece be placed on the board such that it is safe from attack from the queen?

A 32

B 35

C 36

D 37

Answer: C

Explanation:

Downloaded from cracku.in

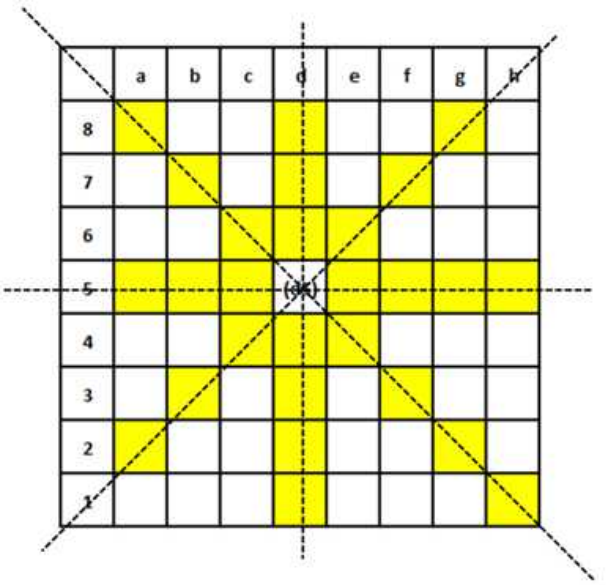

From the diagram we can see that the number of positions those are safe from queen's attack = 6 + 5 + 5 + 5 + 5 + 5 + 5 = 36. Therefore, option C is the correct answer.

Instructions

Eight friends: Ajit, Byomkesh, Gargi, Jayanta, Kikira, Manik, Prodosh and Tapesh are going to Delhi from Kolkata by a flight operated by Cheap Air. In the flight, sitting is arranged in 30 rows, numbered 1 to 30, each consisting of 6 seats, marked by letters A to F from left to right, respectively. Seats A to C are to the left of the aisle (the passage running from the front of the aircraft to the back), and seats D to F are to the right of the aisle. Seats A and F are by the windows and referred to as Window seats, C and D are by the aisle and are referred to as Aisle seats while B and E are referred to as Middle seats. Seats marked by consecutive letters are called consecutive seats (or seats next to each other). A seat number is a combination of the row number, followed by the letter indicating the position in the row; e.g., 1A is the left window seat in the first row, while 12E is the right middle seat in the 12th row.
Cheap Air charges Rs. 1000 extra for any seats in Rows 1, 12 and 13 as those have extra legroom. For Rows 2- 10, it charges Rs. 300 extra for Window seats and Rs. 500 extra for Aisle seats. For Rows 11 and 14 to 20, it
charges Rs. 200 extra for Window seats and Rs. 400 extra for Aisle seats. All other seats are available at no extra charge.
The following are known:
1. The eight friends were seated in six different rows.
2. They occupied 3 Window seats, 4 Aisle seats and 1 Middle seat.
3. Seven of them had to pay extra amounts, totaling to Rs. 4600, for their choices of seat. One of them did not pay any additional amount for his/her choice of seat.
4. Jayanta, Ajit and Byomkesh were sitting in seats marked by the same letter, in consecutive rows in increasing order of row numbers; but all of them paid different amounts for their choices of seat. One of these amounts may be zero.
5. Gargi was sitting next to Kikira, and Manik was sitting next to Jayanta.
6. Prodosh and Tapesh were sitting in seats marked by the same letter, in consecutive rows in increasing order of row numbers; but they paid different amounts for their choices of seat. One of these amounts may be zero.

Question 59

In which row was Manik sitting?

A 10

B 11

C 12

D 13

Answer: A

Explanation:
We are given that Jayanta, Ajit and Byomkesh were sitting in seats marked by the same letter, in consecutive rows in increasing order of row numbers; but all of them paid different amounts for their choices of seat.
Let us see how the friends are supposed to pay for the seats they choose:-
In row 1-1000
In row 2-10 - 300 for window and 500 for aisle

Downloaded from cracku.in

In row 11 - 200 for window and 400 for aisle
In row 12,13 - 1000
In row 14-20 - 200 for window and 400 for aisle
In row 21-30 - 0
Thus, As we can see 10, 11 and 12 are the only consecutive seats in which the amounts is different.
Thus, Jayanth, Ajit and Byomkesh sat in row 10, row 11 and row 12.
Manik sat beside Jayantha and thus Manik is also sitting in row 10.
Now we are given that 7 of the 8 friends paid a total of 4600 Rs.
Let's start with the cases:-
It is obvious that 5 friends cannot pay 1000 Rs for their seat because the amount will exceed 4600
Case 1:- 4 friends pay 1000 Rs each. Thus, the remaining friends will pay 600 Rs.
This is possible only when each of them pay 200 Rs.
So the case is- 1000*4 , 200*3
Case 2 :- 3 friends pay 1000 Rs each. Thus, the remaining friends will pay 1600 Rs.
There are 2 cases where this is possible:-
1000*3, 500*2, 400, 200
1000*3, 400*4
Case 3:- 2 friends pay 1000 Rs each. Thus, the remaining 5 friends will pay 2600 Rs.
This is not possible as each friend can pay a maximum of 500 Rs.
Thus, the possible cases are
1000*4 , 200*3
1000*3, 500*2, 400, 200
1000*3, 400*4
As there is no case in which a friend has to pay 300 Rs thus, Jayantha must be sitting in row 10 aisle seat.
Thus, Jayantha paid 500 Rs.
Thus, the case is:-
1000*3, 500*2, 400, 200
Thus, Manik must have also paid 500 sitting in row 10 aisle seat
Ajit must be sitting in row 11 aisle seat paying 400 Rs.
Byomyesh must be sitting row 12 aisle seat paying 1000 Rs.
Thus, among Gargi, Kikira, Pradosh and Tapesh 2 must have paid 1000, 1 must have paid 200 and the remaining person must have paid nothing.
Now we know Gargi and Kikira are sitting adjacent to each other and thus, either both or none of them must have paid 1000 Rs.
Among Pradosh and Tapesh a maximum of 1 person could have paid 1000 Rs.
Thus, the only possible case here is :-
Gargi and Kikira paid 1000 each.
Pradosh is sitting ahead of Tapesh and one of them paid 200 Rs.
Since, both of them were sitting in seats marked by the same letter, in consecutive rows thus, the only possibility is Pradosh sitting in row 20 window seat and paying 200 and Tapesh sitting in row 21 paying nothing.
Thus, the amount paid by each friend is as shown below:

	Amount paid	Row-seat
Gargi	1000	1 or 13
Kikira	1000	1 or 13
Pradosh	200	20-W
Tapesh	0	21
Manik	500	10-A
Jayantha	500	10-A
Ajit	400	11-A
Byomyesh	1000	12-A

Manik is sitting in row 10.

Quantitative Aptitude for CAT Questions (download pdf)

Downloaded from cracku.in

Question 60

How much extra did Jayanta pay for his choice of seat?

A Rs. 300

B Rs. 400

C Rs. 500

D Rs. 1000

Answer: C

Explanation:
We are given that Jayanta, Ajit and Byomkesh were sitting in seats marked by the same letter, in consecutive rows in increasing order of row numbers; but all of them paid different amounts for their choices of seat.
Let us see how the friends are supposed to pay for the seats they choose:-
In row 1-1000
In row 2-10 - 300 for window and 500 for aisle
In row 11 - 200 for window and 400 for aisle
In row 12,13 - 1000
In row 14-20 - 200 for window and 400 for aisle
In row 21-30 - 0
Thus, As we can see 10, 11 and 12 are the only consecutive seats in which the amounts is different.
Thus, Jayanth, Ajit and Byomkesh sat in row 10, row 11 and row 12.
Manik sat beside Jayantha and thus Manik is also sitting in row 10.
Now we are given that 7 of the 8 friends paid a total of 4600 Rs.
Let's start with the cases:-
It is obvious that 5 friends cannot pay 1000 Rs for their seat because the amount will exceed 4600
Case 1:- 4 friends pay 1000 Rs each. Thus, the remaining friends will pay 600 Rs.
This is possible only when each of them pay 200 Rs.
So the case is- 1000*4 , 200*3
Case 2 :- 3 friends pay 1000 Rs each. Thus, the remaining friends will pay 1600 Rs.
There are 2 cases where this is possible:-
1000*3, 500*2, 400, 200
1000*3, 400*4
Case 3:- 2 friends pay 1000 Rs each. Thus, the remaining 5 friends will pay 2600 Rs.
This is not possible as each friend can pay a maximum of 500 Rs.
Thus, the possible cases are
1000*4 , 200*3
1000*3, 500*2, 400, 200
1000*3, 400*4
As there is no case in which a friend has to pay 300 Rs thus, Jayantha must be sitting in row 10 aisle seat.
Thus, Jayantha paid 500 Rs.
Thus, the case is:-
1000*3, 500*2, 400, 200
Thus, Manik must have also paid 500 sitting in row 10 aisle seat
Ajit must be sitting in row 11 aisle seat paying 400 Rs.
Byomyesh must be sitting row 12 aisle seat paying 1000 Rs.
Thus, among Gargi, Kikira, Pradosh and Tapesh 2 must have paid 1000, 1 must have paid 200 and the remaining person must have paid nothing.
Now we know Gargi and Kikira are sitting adjacent to each other and thus, either both or none of them must have paid 1000 Rs.
Among Pradosh and Tapesh a maximum of 1 person could have paid 1000 Rs.
Thus, the only possible case here is :-
Gargi and Kikira paid 1000 each.
Pradosh is sitting ahead of Tapesh and one of them paid 200 Rs.
Since, both of them were sitting in seats marked by the same letter, in consecutive rows thus, the only possibility is Pradosh sitting in row 20 window seat and paying 200 and Tapesh sitting in row 21 paying nothing.
Thus, the amount paid by each friend is as shown below:-

Downloaded from cracku.in

	Amount paid	Row-seat
Gargi	1000	1 or 13
Kikira	1000	1 or 13
Pradosh	200	20-W
Tapesh	0	21
Manik	500	10-A
Jayantha	500	10-A
Ajit	400	11-A
Byomyesh	1000	12-A

Jayanta paid 500 for her choice of seat.

Question 61

How much extra did Gargi pay for her choice of seat?

A 0

B Rs. 300

C Rs. 400

D Rs. 1000

Answer: D

Explanation:
We are given that Jayanta, Ajit and Byomkesh were sitting in seats marked by the same letter, in consecutive rows in increasing order of row numbers; but all of them paid different amounts for their choices of seat.
Let us see how the friends are supposed to pay for the seats they choose:-
In row 1-1000
In row 2-10 - 300 for window and 500 for aisle
In row 11 - 200 for window and 400 for aisle
In row 12,13 - 1000
In row 14-20 - 200 for window and 400 for aisle
In row 21-30 - 0
Thus, As we can see 10, 11 and 12 are the only consecutive seats in which the amounts is different.
Thus, Jayanth, Ajit and Byomkesh sat in row 10, row 11 and row 12.
Manik sat beside Jayantha and thus Manik is also sitting in row 10.
Now we are given that 7 of the 8 friends paid a total of 4600 Rs.
Let's start with the cases:-
It is obvious that 5 friends cannot pay 1000 Rs for their seat because the amount will exceed 4600
Case 1:- 4 friends pay 1000 Rs each. Thus, the remaining friends will pay 600 Rs.
This is possible only when each of them pay 200 Rs.
So the case is- 1000*4 , 200*3
Case 2 :- 3 friends pay 1000 Rs each. Thus, the remaining friends will pay 1600 Rs.
There are 2 cases where this is possible:-
1000*3, 500*2, 400, 200
1000*3, 400*4
Case 3:- 2 friends pay 1000 Rs each. Thus, the remaining 5 friends will pay 2600 Rs.
This is not possible as each friend can pay a maximum of 500 Rs.
Thus, the possible cases are
1000*4 , 200*3
1000*3, 500*2, 400, 200
1000*3, 400*4

Downloaded from cracku.in

As there is no case in which a friend has to pay 300 Rs thus, Jayantha must be sitting in row 10 aisle seat.
Thus, Jayantha paid 500 Rs.
Thus, the case is:-
1000*3, 500*2, 400, 200
Thus, Manik must have also paid 500 sitting in row 10 aisle seat
Ajit must be sitting in row 11 aisle seat paying 400 Rs.
Byomyesh must be sitting row 12 aisle seat paying 1000 Rs.
Thus, among Gargi, Kikira, Pradosh and Tapesh 2 must have paid 1000, 1 must have paid 200 and the remaining person must have paid nothing.
Now we know Gargi and Kikira are sitting adjacent to each other and thus, either both or none of them must have paid 1000 Rs.
Among Pradosh and Tapesh a maximum of 1 person could have paid 1000 Rs.
Thus, the only possible case here is :-
Gargi and Kikira paid 1000 each.
Pradosh is sitting ahead of Tapesh and one of them paid 200 Rs.
Since, both of them were sitting in seats marked by the same letter, in consecutive rows thus, the only possibility is Pradosh sitting in row 20 window seat and paying 200 and Tapesh sitting in row 21 paying nothing.
Thus, the amount paid by each friend is as shown below:-

	Amount paid	Row-seat
Gargi	1000	1 or 13
Kikira	1000	1 or 13
Pradosh	200	20-W
Tapesh	0	21
Manik	500	10-A
Jayantha	500	10-A
Ajit	400	11-A
Byomyesh	1000	12-A

Gargi paid 1000 rs for her choice of seat

Question 62

Who among the following did not pay any extra amount for his his/her choice of seat?

A Kikira

B Manik

C Gargi

D Tapesh

Answer: D

Explanation:
We are given that Jayanta, Ajit and Byomkesh were sitting in seats marked by the same letter, in consecutive rows in increasing order of row numbers; but all of them paid different amounts for their choices of seat.

Let us see how the friends are supposed to pay for the seats they choose:-
In row 1-1000
In row 2-10 - 300 for window and 500 for aisle
In row 11 - 200 for window and 400 for aisle
In row 12,13 - 1000
In row 14-20 - 200 for window and 400 for aisle
In row 21-30 - 0
Thus, As we can see 10, 11 and 12 are the only consecutive seats in which the amounts is different.

Downloaded from cracku.in

Thus, Jayanth, Ajit and Byomkesh sat in row 10, row 11 and row 12.
Manik sat beside Jayantha and thus Manik is also sitting in row 10.
Now we are given that 7 of the 8 friends paid a total of 4600 Rs.
Let's start with the cases:-
It is obvious that 5 friends cannot pay 1000 Rs for their seat because the amount will exceed 4600
Case 1:- 4 friends pay 1000 Rs each. Thus, the remaining friends will pay 600 Rs.
This is possible only when each of them pay 200 Rs.
So the case is- 1000*4 , 200*3
Case 2 :- 3 friends pay 1000 Rs each. Thus, the remaining friends will pay 1600 Rs.
There are 2 cases where this is possible:-
1000*3, 500*2, 400, 200
1000*3, 400*4
Case 3:- 2 friends pay 1000 Rs each. Thus, the remaining 5 friends will pay 2600 Rs.
This is not possible as each friend can pay a maximum of 500 Rs.
Thus, the possible cases are
1000*4 , 200*3
1000*3, 500*2, 400, 200
1000*3, 400*4
As there is no case in which a friend has to pay 300 Rs thus, Jayantha must be sitting in row 10 aisle seat.
Thus, Jayantha paid 500 Rs.
Thus, the case is:-
1000*3, 500*2, 400, 200
Thus, Manik must have also paid 500 sitting in row 10 aisle seat
Ajit must be sitting in row 11 aisle seat paying 400 Rs.
Byomyesh must be sitting row 12 aisle seat paying 1000 Rs.
Thus, among Gargi, Kikira, Pradosh and Tapesh 2 must have paid 1000, 1 must have paid 200 and the remaining person must have paid nothing.
Now we know Gargi and Kikira are sitting adjacent to each other and thus, either both or none of them must have paid 1000 Rs.
Among Pradosh and Tapesh a maximum of 1 person could have paid 1000 Rs.
Thus, the only possible case here is :-
Gargi and Kikira paid 1000 each.
Pradosh is sitting ahead of Tapesh and one of them paid 200 Rs.
Since, both of them were sitting in seats marked by the same letter, in consecutive rows thus, the only possibility is Pradosh sitting in row 20 window seat and paying 200 and Tapesh sitting in row 21 paying nothing.
Thus, the amount paid by each friend is as shown below:-

	Amount paid	Row-seat
Gargi	1000	1 or 13
Kikira	1000	1 or 13
Pradosh	200	20-W
Tapesh	0	21
Manik	500	10-A
Jayantha	500	10-A
Ajit	400	11-A
Byomyesh	1000	12-A

Tapesh did not paid any amount.

Top MBA Colleges

Instructions

A high security research lab requires the researchers to set a pass key sequence based on the scan of the five fingers of their left hands. When an employee first joins the lab, her fingers are scanned in an order of her choice, and then when she wants to re-enter the facility, she has to scan the five fingers in the same sequence.

Downloaded from cracku.in

The lab authorities are considering some relaxations of the scan order requirements, since it is observed that some employees often get locked-out because they forget the sequence.

Question 63

The lab has decided to allow a variation in the sequence of scans of the five fingers so that at most two scans (out of five) are out of place. For example, if the original sequence is Thumb (T), index finger (I), middle finger (M), ring finger (R) and little finger (L) then TLMRI is also allowed, but TMRLI is not.
How many different sequences of scans are allowed for any given person's original scan?

Answer:11

Explanation:
Let the original sequence be TIMRL

Two fingers can be out of place. This can be done if and only if two fingers interchange their position. These two can be selected in ${}^5C_2 = 10$ ways. In addition to these, the original sequence will also be accepted. Hence the total number of acceptable sequences = 10 + 1 = 11

Question 64

The lab has decided to allow variations of the original sequence so that input of the scanned sequence of five fingers is allowed to vary from the original sequence by one place for any of the fingers. Thus, for example, if TIMRL is the original sequence, then ITRML is also allowed, but LIMRT is not.
How many different sequences are allowed for any given person's original scan?

A 7

B 5

C 8

D 13

Answer: C

Explanation:
Input of the scanned sequence of five fingers is allowed to vary from the original sequence by one place for any of the fingers. This can be achieved only when two consecutive fingers are interchanged. Let the original sequence be TIMRL
Case 1: Only a set of two consecutive numbers are interchanged.
They can be selected in 5-1 = 4 ways
Case 2: Two sets of two consecutive numbers are interchanged.
(i) TI are interchanged, => (MR, RL) => 2 ways
(ii) IM are interchanged => (RL) => 1 way
Total no of ways possible = 4 + 2 + 1 = 7

Including the original sequence, we get the total number of allowed combinations as 8

Question 65

The lab has now decided to require six scans in the pass key sequence, where exactly one finger is scanned twice, and the other fingers are scanned exactly once, which can be done in any order. For example, a possible sequence is TIMTRL.
Suppose the lab allows a variation of the original sequence (of six inputs) where at most two scans (out of six) are out of place, as long as the finger originally scanned twice is scanned twice and other fingers are scanned once.
How many different sequences of scans are allowed for any given person's original scan?

Answer:15

Explanation:
There can be two scans out of place.

TIMTRL is the original sequence.

If T is interchanged: There will be four ways: ITMTRL, MITTRL, RIMTTL, LIMTRT

If I is interchanged: There will be four ways

Downloaded from cracku.in

If M is interchanged: There will be three ways

If T is interchanged: There will be two ways

If R is interchanged: There will be one way

Total 14.

Another sequence allowed is original, So total 15 ways.

Join MBA Telegram Group

Question 66

The lab has now decided to require six scans in the pass key sequence, where exactly one finger is scanned twice, and the other fingers are scanned exactly once, which can be done in any order. For example, a possible sequence is TIMTRL.
Suppose the lab allows a variation of the original sequence (of six inputs) so that input in the form of scanned sequence of six fingers is allowed to vary from the original sequence by one place for any of the fingers, as long as the finger originally scanned twice is scanned twice and other fingers are scanned once.
How many different sequences of scans are allowed if the original scan sequence is LRLTIM?

A 8

B 11

C 13

D 14

Answer: C

Explanation:
1. If original sequence is given.

2. If either of LR, RL, LT, TI, IM is interchanged => 5 ways.

3. If LR and LT and IM interchanged. The sequence will look like: RLTLMI

4. If LR and LT are interchanged.

5. If LR and TI are interchanged.

6. If LR and IM are interchanged.

7. If RL and TI are interchanged.

8. If RL and IM are interchanged.

9. If LT and IM are interchanged.

Total 13 ways possible.

Enroll for Excellent CAT/MBA courses

Quant

Instructions
For the following questions answer them individually

Question 67

The numbers 1, 2, ..., 9 are arranged in a 3 X 3 square grid in such a way that each number occurs once and the entries along each column, each row, and each of the two diagonals add up to the same value.

If the top left and the top right entries of the grid are 6 and 2, respectively, then the bottom middle entry is

Answer:3

Explanation:
According to the question each column, each row, and each of the two diagonals of the 3X3 matrix add up to the same value. This value

Downloaded from cracku.in

must be 15.

Let us consider the matrix as shown below:

6		2

Now we'll try substituting values from 1 to 9 in the exact middle grid shown as 'x'.

If x = 1 or 3, then the value in the left bottom grid will be more than 9 which is not possible.

x cannot be equal to 2.

If x = 4, value in the left bottom grid will be 9. But then addition of first column will come out to be more than 15. Hence, not possible.

If x=5, we get the grid as shown below:

6	7	2
1	5	9
8	3	4

Hence, for x = 5 all conditions are satisfied. We see that the bottom middle entry is 3.

Hence, 3 is the correct answer.

Cracku CAT Success Stories

Question 68

In a 10 km race, A, B, and C, each running at uniform speed, get the gold, silver, and bronze medals, respectively. I f A beats B by 1 km and B beats C by 1 km, then by how many metres does A beat C?

Answer:1900

Explanation:
By the time A traveled 10 KM, B traveled 9 KM
Hence $Speed_A : Speed_B = 10 : 9$
Similarly $Speed_B : Speed_C = 10 : 9$
Hence $Speed_A : Speed_B : Speed_C = 100 : 90 : 81$
Hence by the time A traveled 10 KMs , C should have traveled 8.1 KMs
So A beat C by 1.9 KMs = 1900 Mts

Question 69

Bottle 1 contains a mixture of milk and water in 7: 2 ratio and Bottle 2 contains a mixture of milk and water in 9: 4 ratio. In what ratio of volumes should the liquids in Bottle 1 and Bottle 2 be combined to obtain a mixture of milk and water in 3:1 ratio?

A 27:14

B 27:13

C 27:16

D 27:18

Answer: B

Explanation:
The ratio of milk and water in Bottle 1 is 7:2 and the ratio of milk and water in Bottle 2 is 9:4
Therefore, the proportion of milk in Bottle 1 is $\frac{7}{9}$ and the proportion of milk in Bottle 2 is $\frac{9}{13}$

Downloaded from cracku.in

Let the ratio in which they should be mixed be equal to X:1.

Hence, the total volume of milk is $\frac{7X}{9} + \frac{9}{13}$

The total volume of water is $\frac{2X}{9} + \frac{4}{13}$

They are in the ratio 3:1

Hence, $\frac{7X}{9} + \frac{9}{13} = 3 * (\frac{2X}{9} + \frac{4}{13})$

Therefore, $91X + 81 = 78X + 108$

Therefore $X = \frac{27}{13}$

Question 70

Arun drove from home to his hostel at 60 miles per hour. While returning home he drove half way along the same route at a speed of 25 miles per hour and then took a bypass road which increased his driving distance by 5 miles, but allowed him to drive at 50 miles per hour along this bypass road. If his return journey took 30 minutes more than his onward journey, then the total distance traveled by him is

A 55 miles

B 60 miles

C 65 miles

D 70 miles

Answer: C

Explanation:

Let the distance between the home and office be $2x$ miles

Time taken for going in the morning = $\frac{2x}{60}$ hrs

Time taken for going back in the evening = $\frac{x}{25} + \frac{x+5}{50}$. hrs

It is given that he took 30 minutes (0.5 hrs) more in the evening

Hence $\frac{2x}{60}$ hrs + 0.5 = $\frac{x}{25} + \frac{x+5}{50}$

Solving for x, we get x = 15 miles.

Total distance traveled = 2x + x + x + 5 = 4x + 5 = 65 Miles

Subscribe to MBA Exams Youtube Channel

Question 71

Out of the shirts produced in a factory, 15% are defective, while 20% of the rest are sold in the domestic market. If the remaining 8840 shirts are left for export, then the number of shirts produced in the factory is

A 13600

B 13000

C 13400

D 14000

Answer: B

Explanation:

Let the total number of shirts be x. Hence number of non defective shirts = x - 15% of x = 0.85x

Number of shirts left for export = No of non defective shirts - number of shirts sold in domestic market

= No of non defective shirts - 20% of No of non defective shirts

= 80% of No of non defective shirts

Hence 8840 = 0.8 * (0.85x) . Solving for x we get, x = 13000

Downloaded from cracku.in

Question 72

The average height of 22 toddlers increases by 2 inches when two of them leave this group. If the average height of these two toddlers is one-third the average height of the original 22, then the average height, in inches, of the remaining 20 toddlers is

A 30

B 28

C 32

D 26

Answer: C

Explanation:
Let the average height of 22 toddlers be 3x.
Sum of the height of 22 toddlers = 66x
Hence average height of the two toddlers who left the group = x
Sum of the height of the remaining 20 toddlers = 66x - 2x = 64x
Average height of the remaining 20 toddlers = 64x/20 = 3.2x
Difference = 0.2x = 2 inches => x = 10 inches
Hence average height of the remaining 20 toddlers = 3.2x = 32 inches

Question 73

The manufacturer of a table sells it to a wholesale dealer at a profit of 10%. The wholesale dealer sells the table to a retailer at a profit of 30% Finally, the retailer sells it to a customer at a profit of 50%. If the customer pays Rs 4290 for the table, then its manufacturing cost (in Rs) is

A 1500

B 2000

C 2500

D 3000

Answer: B

Explanation:
Let the manufacturing price of the table = x
Hence the price at which the wholesaler bought from the manufacturer = $1.1 \times x$
The price at which the retailer bought from the wholesaler = $1.3 \times 1.1 \times x$
The price at which the customer bought from the retailer = $1.5 \times 1.3 \times 1.1 \times x$
$1.5 \times 1.3 \times 1.1 \times x = 4290$
=> x = 2000

Join CAT 2022 Online Coaching

Question 74

A tank has an inlet pipe and an outlet pipe. If the outlet pipe is closed then the inlet pipe fills the empty tank in 8 hours. If the outlet pipe is open then the inlet pipe fills the empty tank in 10 hours. If only the outlet pipe is open then in how many hours the full tank becomes half-full?

A 20

B 30

C 40

D 45

Downloaded from cracku.in

Answer: A

Explanation:
Let the time taken by the outlet pipe to empty = x hours
Then, $\frac{1}{8} - \frac{1}{x} = \frac{1}{10}$
=> $x = 40$
Hence time taken by the outlet pipe to make the tank half-full = 40/2 = 20 hour

Question 75

Mayank buys some candies for Rs 15 a dozen and an equal number of different candies for Rs 12 a dozen. He sells all for Rs 16.50 a dozen and makes a profit of Rs 150. How many dozens of candies did he buy altogether?

A 50

B 30

C 25

D 45

Answer: A

Explanation:
Let the number of dozens of candies he bought of each variety be x
Hence total cost = 12x + 15x = 27x
Total selling price = 16.50*2x = 33x
Profit = 33x - 27x = 6x
Given 6x = 150 => x = 25
Hence he bought 50 dozens of candies in total

Question 76

In a village, the production of food grains increased by 40% and the per capita production of food grains increased by 27% during a certain period. The percentage by which the population of the village increased during the same period is nearest to

A 16

B 13

C 10

D 7

Answer: C

Explanation:
Let initial population and production be x,y and final population be z
Final production = 1.4y, final percapita = 1.27 times initial percapita
=> $\frac{1.4y}{z} = 1.27 \times \frac{y}{x}$
=> $\frac{z}{x} = \frac{1.4}{1.27} \approx 1.10$
Hence the percentage increase in population = 10%

Take 3 Free CAT Mocks (With Solutions)

Question 77

If a, b, c are three positive integers such that a and b are in the ratio 3 : 4 while b and c are in the ratio 2:1, then which one of the following is a possible value of (a + b + c)?

A 201

Downloaded from cracku.in

B 205

C 207

D 210

Answer: C

Explanation:
a : b = 3:4 and b : c = 2:1 => a:b:c = 3:4:2
=> a = 3x, b = 4x , c = 2x
=> a + b + c = 9x
=> a + b + c is a multiple of 9.
From the given options only, option C is a multiple of 9

Question 78

A motorbike leaves point A at 1 pm and moves towards point B at a uniform speed. A car leaves point B at 2 pm and moves towards point A at a uniform speed which is double that of the motorbike. They meet at 3:40 pm at a point which is 168 km away from A. What is the distance, in km, between A and B7

A 364

B 378

C 380

D 388

Answer: B

Explanation:
Let the distance traveled by the car be x KMs
Distance traveled by the bike = 168 KMs
Speed of car is double the speed of bike
=> $\frac{x}{3:40-2:00}$ = $2 \times \frac{168}{3:40-1:00}$
=> $\frac{x}{100}$ = $2 \times \frac{168}{160}$
=> x = 210
Hence the distance between A and B is x + 168 = 378 KMs

Question 79

Amal can complete a job in 10 days and Bimal can complete it in 8 days. Amal, Bimal and Kamal together complete the job in 4 days and are paid a total amount of Rs 1000 as remuneration. If this amount is shared by them in proportion to their work, then Kamal's share, in rupees, is

A 100

B 200

C 300

D 400

Answer: A

Explanation:
Let the time take by kamal to complete the task be x days.
Hence we have $\frac{1}{10} + \frac{1}{8} + \frac{1}{x} = \frac{1}{4}$
=> x = 40 days.
Ratio of the work done by them = $\frac{1}{10} : \frac{1}{8} : \frac{1}{40}$ = 4 : 5 : 1
Hence the wage earned by Kamal = 1/10 * 1000 = 100

Downloaded from cracku.in

Question 80

Consider three mixtures — the first having water and liquid A in the ratio 1:2, the second having water and liquid B in the ratio 1:3, and the third having water and liquid C in the ratio 1:4. These three mixtures of A, B, and C, respectively, are further mixed in the proportion 4: 3: 2. Then the resulting mixture has

A The same amount of water and liquid B

B The same amount of liquids B and C

C More water than liquid B

D More water than liquid A

Answer: C

Explanation:

The proportion of water in the first mixture is $\frac{1}{3}$

The proportion of Liquid A in the first mixture is $\frac{2}{3}$

The proportion of water in the second mixture is $\frac{1}{4}$

The proportion of Liquid B in the second mixture is $\frac{3}{4}$

The proportion of water in the third mixture is $\frac{1}{5}$

The proportion of Liquid C in the third mixture is $\frac{4}{5}$

As they are mixed in the ratio 4:3:2, the final amount of water is $4 \times \frac{1}{3} + 3 \times \frac{1}{4} + 2 \times \frac{1}{5} = \frac{149}{60}$

The final amount of Liquid A in the mixture is $4 \times \frac{2}{3} = \frac{8}{3}$

The final amount of Liquid B in the mixture is $3 \times \frac{3}{4} = \frac{9}{4}$

The final amount of Liquid C in the mixture is $2 \times \frac{4}{5} = \frac{8}{5}$

Hence, the ratio of Water : A : B : C in the final mixture is $\frac{149}{60} : \frac{8}{3} : \frac{9}{4} : \frac{8}{5} = 149 : 160 : 135 : 96$

From the given choices, only option C is correct.

Question 81

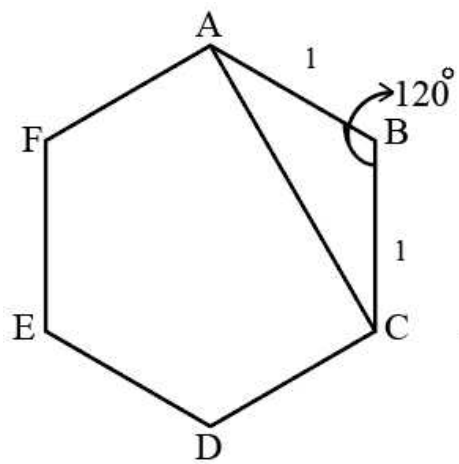

Let ABCDEF be a regular hexagon with each side of length 1 cm. The area (in sq cm) of a square with AC as one side is

A $3\sqrt{2}$

B 3

C 4

D $\sqrt{3}$

Answer: B

Explanation:

Downloaded from cracku.in

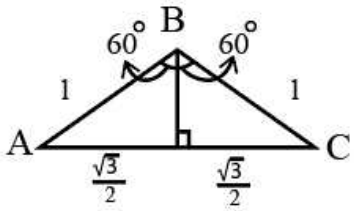

The length of the diagonals of a regular hexagon with side s are $\sqrt{3}s$.
Here length of AC = $\sqrt{3}s$ = $\sqrt{3}$ cms
Hence area of the square = $\sqrt{3}^2$ = 3 sq cm

Question 82

The base of a vertical pillar with uniform cross section is a trapezium whose parallel sides are of lengths 10 cm and 20 cm while the other two sides are of equal length. The perpendicular distance between the parallel sides of the trapezium is 12 cm. If the height of the pillar is 20 cm, then the total area, in sq cm, of all six surfaces of the pillar is

A 1300

B 1340

C 1480

D 1520

Answer: C

Explanation:

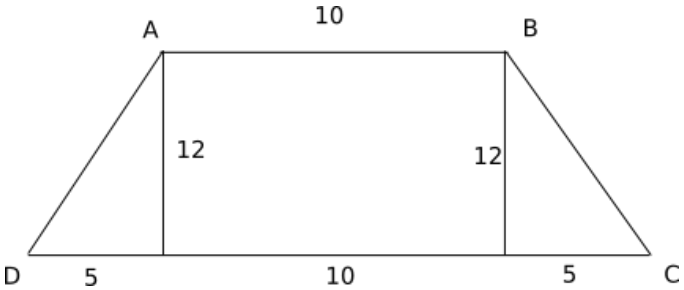

See the diagram below

Length of side AD = $\sqrt{12^2 + 5^2 } = 13$
Area of the trapezium = 12 * (10 + 20)/2 = 180
Perimeter of the trapezium = 10 + 20 + 13 + 13 = 56
Area of the sides of the pillar = 56 * height = 56 * 20 = 1120.
Total are of the pillar = 1120 + area of base + area of the top = 1120 + 180 + 180 = 1480

Free CAT Preparation Video Lectures

Question 83

The points (2, 5) and (6, 3) are two end points of a diagonal of a rectangle. If the other diagonal has the equation y =3x+c,then c is

A -5

B -6

Downloaded from cracku.in

C -7

D -8

Answer: D

Explanation:

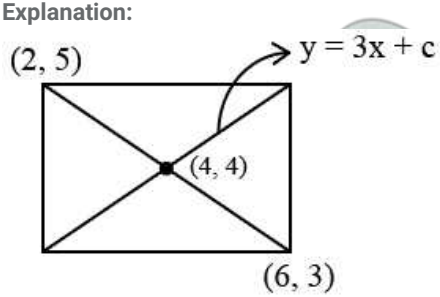

The midpoint of one diagonal lies on the other diagonal.

Midpoint is ((2+6)/2, (5+3)/2) = (4,4)
Hence 4 = 3 * 4 + c => c = -8

Question 84

ABCD is a quadrilateral inscribed in a circle with centre O such that O lies inside the quadrilateral. If $\angle COD = 120$ degrees and $\angle BAC = 30$ degrees, then the value of $\angle BCD$ (in degrees) is

Answer:90

Explanation:
$\angle COD = 120$ => $\angle CAD = 120/2 = 60$ (The angle subtended by the chord DC at the major arc is half the angle subtended at the centre of the circle.)
$\angle BAC = 30$
$\angle BAD = \angle BAC + \angle CAD$ = 30 + 60 = 90.
$\angle BCD = 180 - \angle BAD$ = 180 - 90 = 90

Question 85

If three sides of a rectangular park have a total length 400 ft, then the area of the park is maximum when the length (in ft) of its longer side is

Answer:200

Explanation:
Let the length and breadth of the park be l,b, l > b
Case 1: 2l + b = 400
Area = lb. Area is maximum when 2l * b is maximum, which is maximum when 2l = b (using AM $\geq$ GM inequality) => l = 100, b = 200.
Which can't happen since l > b

Case 2: l + 2b = 400
Area = lb. Area is maximum when l *2 b is maximum, which is maximum when l = 2b (using AM $\geq$ GM inequality) => l = 200, b = 100.

Hence length of the longer side is 200 ft

Free CAT Exam Preparation App

Question 86

Let P be an interior point of a right-angled isosceles triangle ABC with hypotenuse AB. If the perpendicular distance of P from each of AB,BC,and CA is $4(\sqrt{2}-1)$ cm,then the area, in sq cm, of the triangle ABC is

Answer:16

Downloaded from cracku.in

Explanation:
Let the length of non-hypotenuse sides of the right angled triangle be a. Then the hypotenuse h = $\sqrt{2}a$
P is equidistant from all the side of the triangle. Hence P is the incenter and the perpendicular distance is the inradius.
In a right angled triangle, inradius = $\frac{a+b-h}{2}$
=> $\frac{a+a-\sqrt{2}a}{2} = 4(\sqrt{2}-1)$
=> $\sqrt{2}a(\sqrt{2}-1) = 8(\sqrt{2}-1)$
=> $a = 4\sqrt{2}$
Area of the triangle = $\frac{1}{2}a^2$ = 16 sq cm

Question 87

If the product of three consecutive positive integers is 15600 then the sum of the squares of these integers is

A 1777

B 1785

C 1875

D 1877

Answer: D

Explanation:
$(x-1)x(x+1) = 15600$
=> $x^3 - x = 15600$
The nearest cube to 15600 is 15625 = 25^3
We can verify that x = 25 satisfies the equation above.
Hence the three numbers are 24, 25, 26. Sum of their squares = 1877

Question 88

If x is a real number such that $\log_3 5 = \log_5(2+x)$, then which of the following is true?

A 0 < x < 3

B 23 < x < 30

C x > 30

D 3 < x < 23

Answer: D

Explanation:
$1 < \log_3 5 < 2$
=> $1 < \log_5(2+x) < 2$
=> $5 < 2+x < 25$
=> $3 < x < 23$

CAT Formulas PDF [Download Now]

Question 89

Let $f(x) = x^2$ and $g(x) = 2^x$, for all real x. Then the value of f[f(g(x)) + g(f(x))] at x = 1 is

A 16

B 18

C 36

Downloaded from cracku.in

D 40

Answer: C

Explanation:
$f[f(g(1)) + g(f(1))]$
= $f[f(2^1) + g(1^2)]$
= $f[f(2) + g(1)]$
= $f[2^2 + 2^1]$
= $f(6)$
= $6^2 = 36$

Question 90

The minimum possible value of the sum of the squares of the roots of the equation $x^2 + (a+3)x - (a+5) = 0$ is

A 1

B 2

C 3

D 4

Answer: C

Explanation:
Let the roots of the equation $x^2 + (a+3)x - (a+5) = 0$ be equal to p, q

Hence, $p + q = -(a+3)$ and $p \times q = -(a+5)$

Therefore, $p^2 + q^2 = a^2 + 6a + 9 + 2a + 10 = a^2 + 8a + 19 = (a+4)^2 + 3$

As $(a+4)^2$ is always non negative, the least value of the sum of squares is 3

Question 91

If $9^{x-\frac{1}{2}} - 2^{2x-2} = 4^x - 3^{2x-3}$, then x is

A 3/2

B 2/5

C 3/4

D 4/9

Answer: A

Explanation:
It is given that $9^{x-\frac{1}{2}} - 2^{2x-2} = 4^x - 3^{2x-3}$

Let us try to reduce them to powers of 3 and 2
The given equation can be reduced to $3^{2x-1} + 3^{2x-3} = 2^{2x} + 2^{2x-2}$

Hence, $3^{2x-3} \times 10 = 2^{2x-2} \times 5$
Therefore, $3^{2x-3} = 2^{2x-3}$

This is possible only if $2x - 3 = 0$ or $x = 3/2$

Top-500 Free CAT Questions (With Solutions)

Question 92

If $log(2^a \times 3^b \times 5^c)$ is the arithmetic mean of $log(2^2 \times 3^3 \times 5)$, $log(2^6 \times 3 \times 5^7)$, and $log(2 \times 3^2 \times 5^4)$, then a equals

Downloaded from cracku.in

Answer:3

Explanation:

$log(2^a \times 3^b \times 5^c)$ = $\frac{log(2^2 \times 3^3 \times 5) + log(2^6 \times 3 \times 5^7) + log(2 \times 3^2 \times 5^4)}{3}$

$log(2^a \times 3^b \times 5^c)$ = $\frac{log(2^{2+6+1} \times 3^{3+1+2} \times 5^{1+7+4})}{3}$

$log(2^a \times 3^b \times 5^c)$ = $\frac{log(2^9 \times 3^6 \times 5^{12})}{3}$

$3log(2^a \times 3^b \times 5^c)$ = $log(2^9 \times 3^6 \times 5^{12})$

Hence, 3a = 9 or a = 3

Question 93

Let a_1, a_2, a_3, a_4, a_5 be a sequence of five consecutive odd numbers. Consider a new sequence of five consecutive even numbers ending with $2a_3$

If the sum of the numbers in the new sequence is 450, then a_5 is

Answer:51

Explanation:

Sum of the sequence of even numbers is $2a_3 + (2a_3 - 2) + (2a_3 - 4) + (2a_3 - 6) + (2a_3 - 8) = 450$

=> $10a_3 - 20 = 450$

=> $a_3 = 47$

Hence $a_5 = 47 + 4 = 51$

Question 94

How many different pairs(a,b) of positive integers are there such that $a \geq b$ and $\frac{1}{a} + \frac{1}{b} = \frac{1}{9}$?

Answer:3

Explanation:

$\frac{1}{a} + \frac{1}{b} = \frac{1}{9}$

=> $ab = 9(a + b)$

=> $ab - 9(a + b) = 0$

=> $ab - 9(a + b) + 81 = 81$

=> $(a - 9)(b - 9) = 81, a > b$

Hence we have the following cases,

$a - 9 = 81, b - 9 = 1$ => $(a, b) = (90, 10)$

$a - 9 = 27, b - 9 = 3$ => $(a, b) = (36, 12)$

$a - 9 = 9, b - 9 = 9$ => $(a, b) = (18, 18)$

Hence there are three possible positive integral values of (a,b)

Free CAT Study Material

Question 95

In how many ways can 8 identical pens be distributed among Amal, Bimal, and Kamal so that Amal gets at least 1 pen, Bimal gets at least 2 pens, and Kamal gets at least 3 pens?

Answer:6

Explanation:

After Amal, Bimal and Kamal are given their minimum required pens, the pens left are 8 - (1 + 2 + 3) = 2 pens

Now these two pens have to be divided between three persons so that each person can get zero pens = ${}^{2+3-1}C_{3-1}$ = ${}^4C_2$ = 6

Question 96

How many four digit numbers, which are divisible by 6, can be formed using the digits 0, 2, 3, 4, 6, such that no digit is used more than once and 0 does not occur in the left-most position?

Downloaded from cracku.in

Answer:50

Explanation:
For the number to be divisible by 6, the sum of the digits should be divisible by 3 and the units digit should be even. Hence we have the digits as

Case I: 2, 3, 4, 6
Now the units place can be filled in three ways (2,4,6), and the remaining three places can be filled in 3! = 6 ways.
Hence total number of ways = 3*6 = 18

Case II: 0, 2, 3, 4
case II a: 0 is in the units place => 3! = 6 ways
case II b: 0 is not in the units place => units place can be filled in 2 ways(2,4) , thousands place can be filled in 2 ways (remaining 3 - 0) and remaining can be filled in 2! = 2 ways. Hence total number of ways = 2 * 2 * 2 = 8
Total number of ways in this case = 6 + 8 = 14 ways.

Case III: 0, 2, 4, 6
case III a: 0 is in the units place => 3! = 6 ways

case II b: 0 is not in the units place => units place can be filled in 3 ways(2,4,6) , thousands place can be filled in 2 ways (remaining 3 - 0) and remaining can be filled in 2! = 2 ways. Hence total number of ways = 3 * 2 * 2 = 12
Total number of ways in this case = 6 + 12= 18 ways.

Hence the total number of ways = 18 + 14 + 18 = 50 ways

Question 97

If f(ab) = f(a)f(b) for all positive integers a and b, then the largest possible value of f(1) is

Answer:1

Explanation:
f(1 * 1) = f(1)f(1)
=> f(1) = f(1)f(1)
=> f(1) = 0 or f(1) = 1
Hence maximum value of f(1) is 1

Daily Free CAT Practice Tests

Question 98

Let $f(x) = 2x - 5$ and $g(x) = 7 - 2x$. Then |f(x)+ g(x)| = |f(x)|+ |g(x)| if and only if

A $\frac{5}{2} < x < \frac{7}{2}$

B $x \leq \frac{5}{2}$ or $x \geq \frac{7}{2}$

C $x < \frac{5}{2}$ or $x \geq \frac{7}{2}$

D $\frac{5}{2} \leq x \leq \frac{7}{2}$

Answer: D

Explanation:
$|f(x) + g(x)| = |f(x)| + |g(x)|$ if and only if

case 1: $f(x) \geq 0$ and $g(x) \geq 0$
<=> $2x - 5 \geq 0$ and $7 - 2x \geq 0$
<=> $x \geq \frac{5}{2}$ and $\frac{7}{2} \geq x$
<=> $\frac{5}{2} \leq x \leq \frac{7}{2}$

case 2: $f(x) \leq 0$ and $g(x) \leq 0$

Downloaded from cracku.in

<=> $2x - 5 \leq 0$ and $7 - 2x \leq 0$
<=> $x \leq \frac{5}{2}$ and $\frac{7}{2} \leq x$
So x<=5/2 and x>=7/2 which is not possible.

Hence, answer is

<=> $\frac{5}{2} \leq x \leq \frac{7}{2}$

Question 99

An infinite geometric progression $a_1, a_2, \ldots$ has the property that $a_n = 3(a_{n+1} + a_{n+2} + \ldots)$ for every n $\geq$ 1. If the sum $a_1 + a_2 + a_3 \ldots + = 32$, then a_5 is

A 1/32

B 2/32

C 3/32

D 4/32

Answer: C

Explanation:
Let the common ratio of the G.P. be r.
Hence we have $a_n = 3(a_{n+1} + a_{n+2} + \ldots)$
The sum up to infinity of GP is given by $\frac{a}{1-r}$ where a here is a_{n+1}

=> $a_n = 3(\frac{a_{n+1}}{1-r})$
=> $a_n = 3(\frac{a_n \times r}{1-r})$
=> $r = \frac{1}{4}$
Now, $a_1 + a_2 + a_2 \ldots + = 32$
=> $\frac{a_1}{1-r} = 32$
=> $\frac{a_1}{3/4} = 32$
=> $a_1 = 24$

$a_5 = a_1 \times r^4$
$a_5 = 24 \times (1/4)^4 = \frac{3}{32}$

Question 100

If $a_1 = \frac{1}{2 \times 5}, a_2 = \frac{1}{5 \times 8}, a_3 = \frac{1}{8 \times 11}, \ldots$, then $a_1 + a_2 + a_3 + \ldots + a_{100}$ is

A $\frac{25}{151}$

B $\frac{1}{2}$

C $\frac{1}{4}$

D $\frac{111}{55}$

Answer: A

Explanation:
$a_{100} = \frac{1}{(3 \times 100 - 1) \times (3 \times 100 + 2)} = \frac{1}{299 \times 302}$

$\frac{1}{2 \times 5} = \frac{1}{3} \times \left(\frac{1}{2} - \frac{1}{5}\right)$

$\frac{1}{5 \times 8} = \frac{1}{3} \times \left(\frac{1}{5} - \frac{1}{8}\right)$

$\frac{1}{8 \times 11} = \frac{1}{3} \times \left(\frac{1}{8} - \frac{1}{11}\right)$

Downloaded from cracku.in

....

$\frac{1}{299\times302} = \frac{1}{3} \times \left(\frac{1}{299} - \frac{1}{302}\right)$

Hence $a_1 + a_2 + a_3 + ... + a_{100}$ = $\frac{1}{3} \times \left(\frac{1}{2} - \frac{1}{5}\right)$ + $\frac{1}{3} \times \left(\frac{1}{5} - \frac{1}{8}\right)$ + $\frac{1}{3} \times \left(\frac{1}{8} - \frac{1}{11}\right)$ + ... + $\frac{1}{3} \times \left(\frac{1}{299} - \frac{1}{302}\right)$

= $\frac{1}{3} \times \left(\frac{1}{2} - \frac{1}{302}\right)$

= $\frac{25}{151}$

CAT Syllabus (Download PDF)

Join CAT 2022 Online Coaching

Take 3 Free CAT Mocks (With Solutions)

CAT previous papers (download pdf)

Free CAT Preparation Video Lectures

Free CAT Exam Preparation App

CAT Formulas PDF [Download Now]

Top-500 Free CAT Questions (With Solutions)

Free CAT Study Material

Daily Free CAT Practice Tests

CAT Syllabus (Download PDF)

Free Videos for CAT Preparation

Best Online Coaching for CAT

Get MBA Exam Updates: Whatsapp "CAT" to 7661025559

Important Verbal Ability Questions for CAT (Download PDF)

CAT Percentile Predictor

About CAT exam

Downloaded from cracku.in

Know the CAT Percentile Required for IIM Calls

How to prepare for Logical Reasoning for CAT

Data Interpretation for CAT Questions (download pdf)

Logical Reasoning for CAT Questions (download pdf)

Quantitative Aptitude for CAT Questions (download pdf)

Top MBA Colleges

Join MBA Telegram Group

Enroll for Excellent CAT/MBA courses

Cracku CAT Success Stories

Subscribe to MBA Exams Youtube Channel

Downloaded from cracku.in